MATEMÁTICA

1ª DE 5ª

ACERVO MARI

MDI 209

LIVRO DE MATEMÁTICA

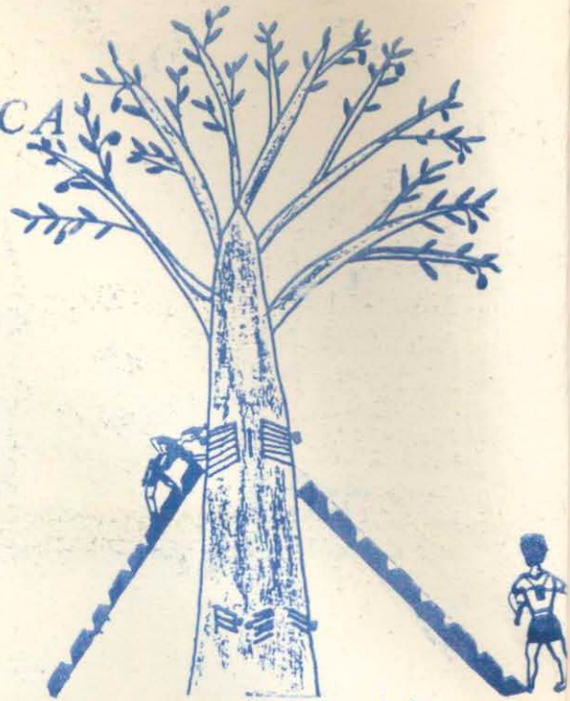

Apresentação

Este livro é o 5º material didático em matemática elaborado pelo setor de educação da CPI/Ac, na busca permanente de construção de um Currículo Índígena diferenciado, com a participação dos professores bilingues e dos assessores de nosso programa.

Ao longo destes 10 anos, contamos com a valiosa colaboração dos seguintes professores de matemática vindos de diferentes estados do Brasil: de São Paulo, Eduardo Sebastianni; do Rio de Janeiro; Abauna Busmyer, Francisco Vieira e Maria Lúcia Ribeiro Martins; de Minas Gerais, Kleber Gesteira Matos.

Atualmente o professor Kleber Matos é o principal responsável pelo Programa de Matemática das Escolas Indígenas do Acre. Ele preparou durante o 12º de formação estes dois livros didáticos: o livro 1, onde a criança irá construir a idéia de número realizando diferentes atividades escritas e jogos. E o livro 2, onde serão introzidas as quatro operações aritiméticas.

Estes materiais serão usados este ano letivo de 93 e reformulados ano que vem, a partir das críticas trazidas pelos professores bilingües e pelos assessores da CPI/Ac em suas visitas às escolas.

Rio Branco 10 de março de 1993.

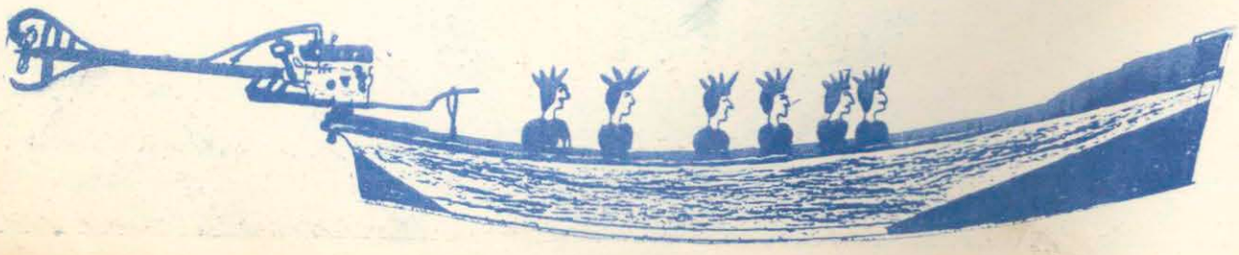

MATEMÁTICA : LIVRO 1

BIBLIOTECA DO MARI
GRUPO DE EDUCAÇÃO INDIGENA
Nº TOMBO C 160

Vamos começar nosso estudo de matemática.

Neste livro vamos aprender o que é número, quais são os números, como fazer numeração e como fazer contas de soma.

Meu Nome:----------
Meu Professor:----------
Minha Área:----------
Minha aldeia:----------
Nome da minha Escola:----------

MDI 209

COLORIR COM A MESMA COR OS BICHOS DE MESMO TAMANHO.

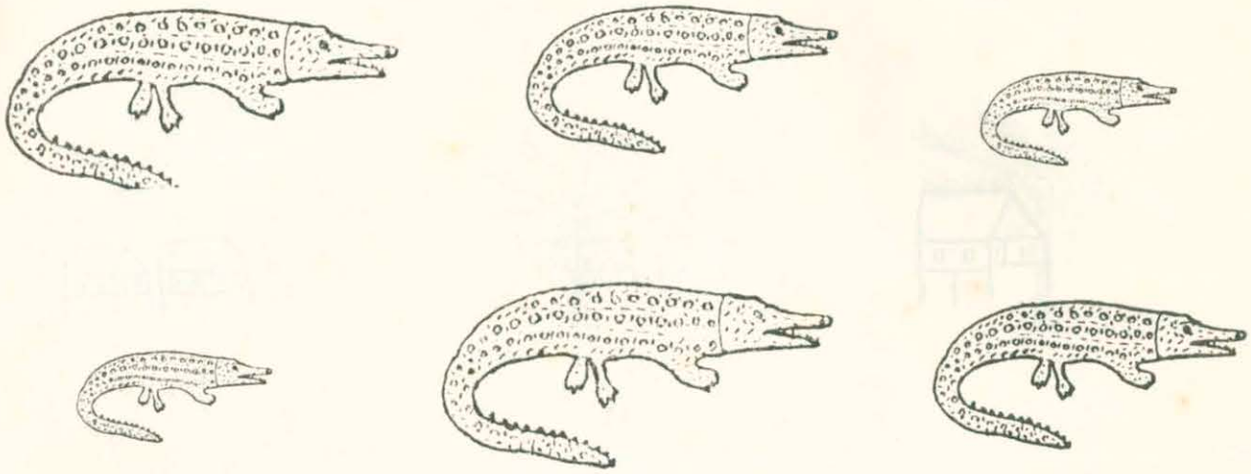

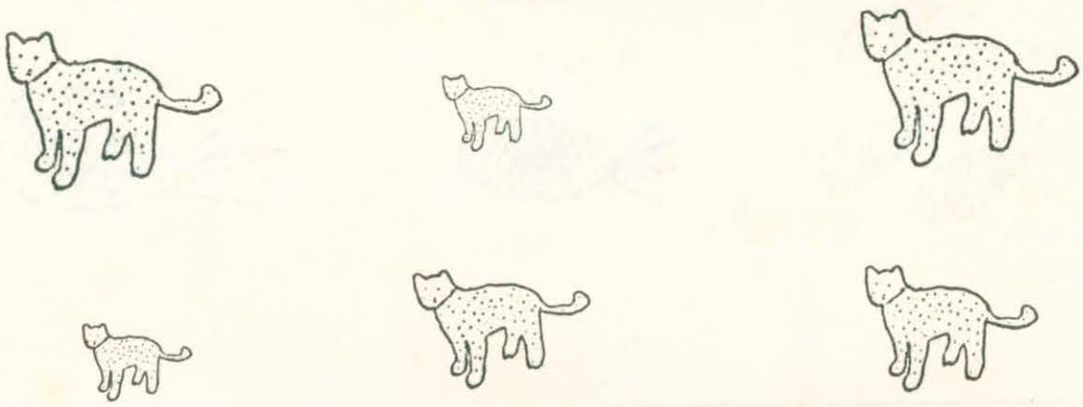

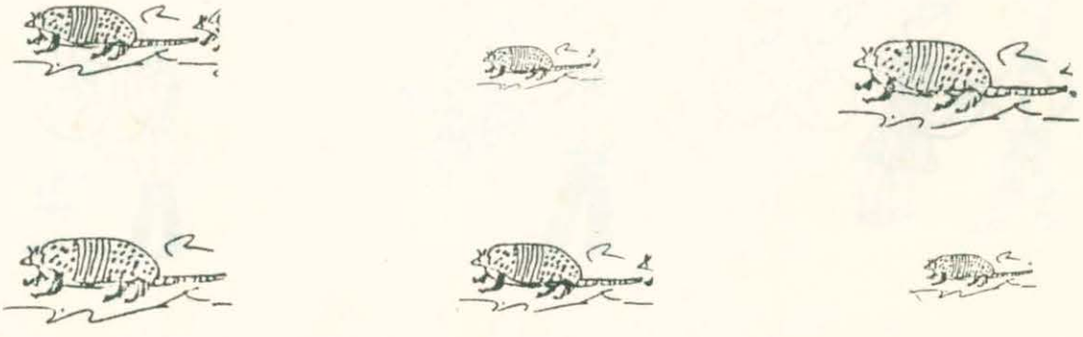

COLORIR O DESENHO MAIOR

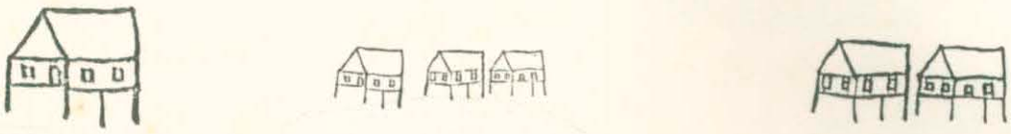

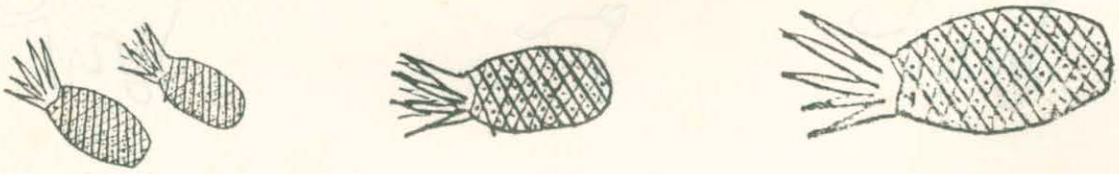

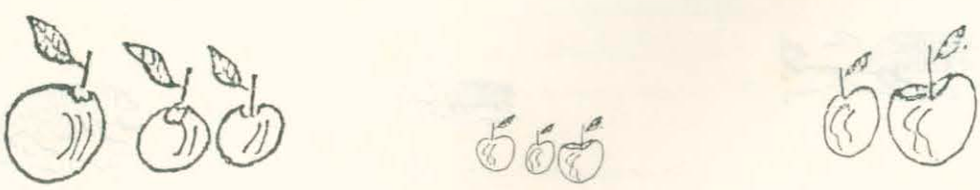

COLORIR O DESENHO MENOR

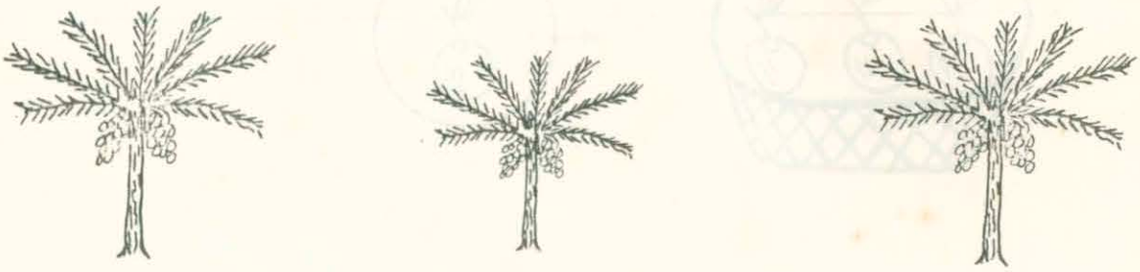

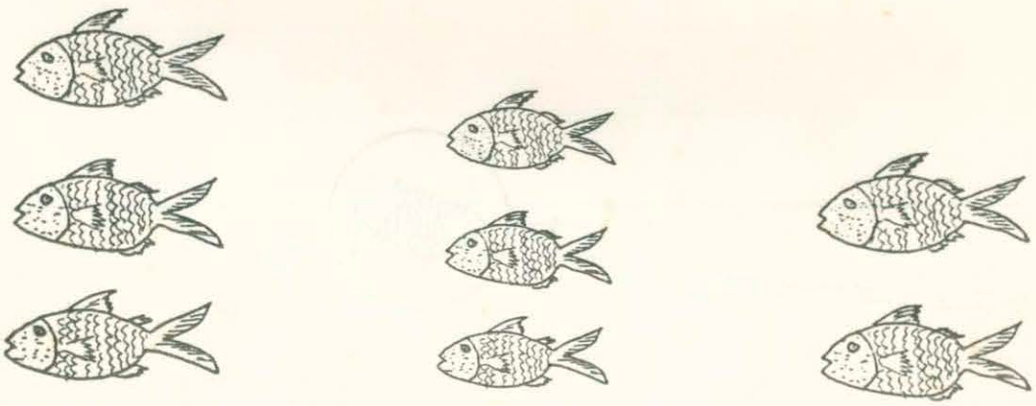

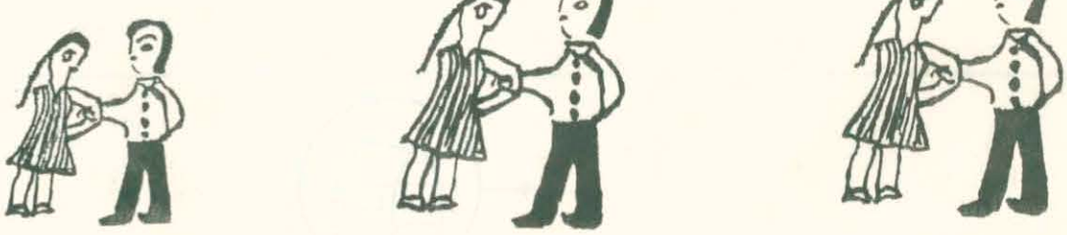

DESENHAR

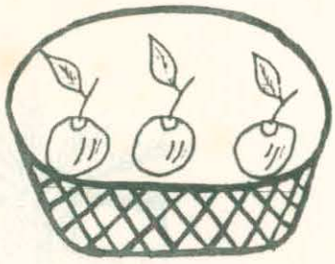

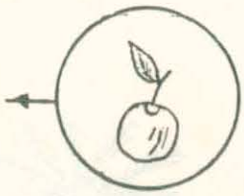

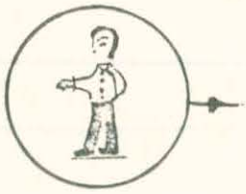

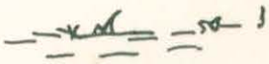

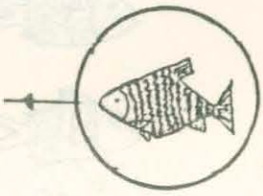

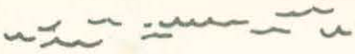

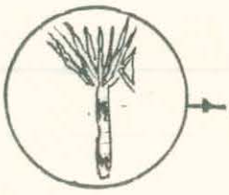

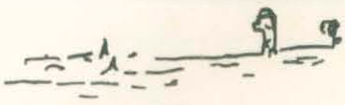

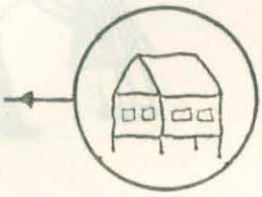

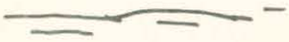

DESENHAR

VER AS FIGURAS

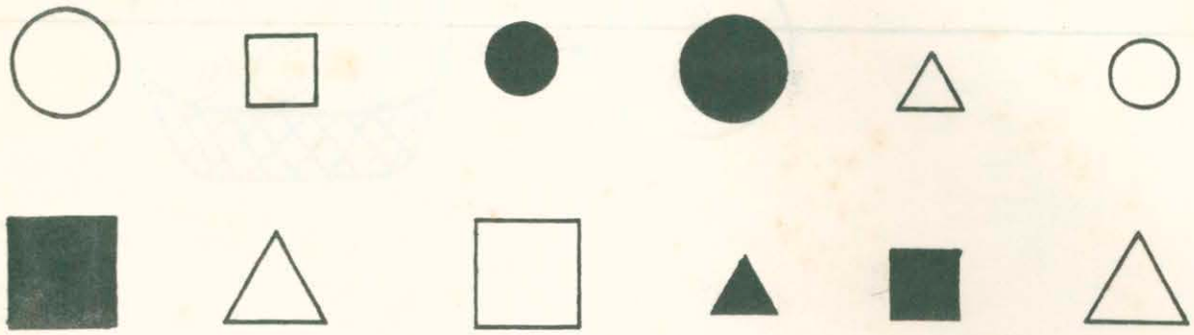

DESENHAR

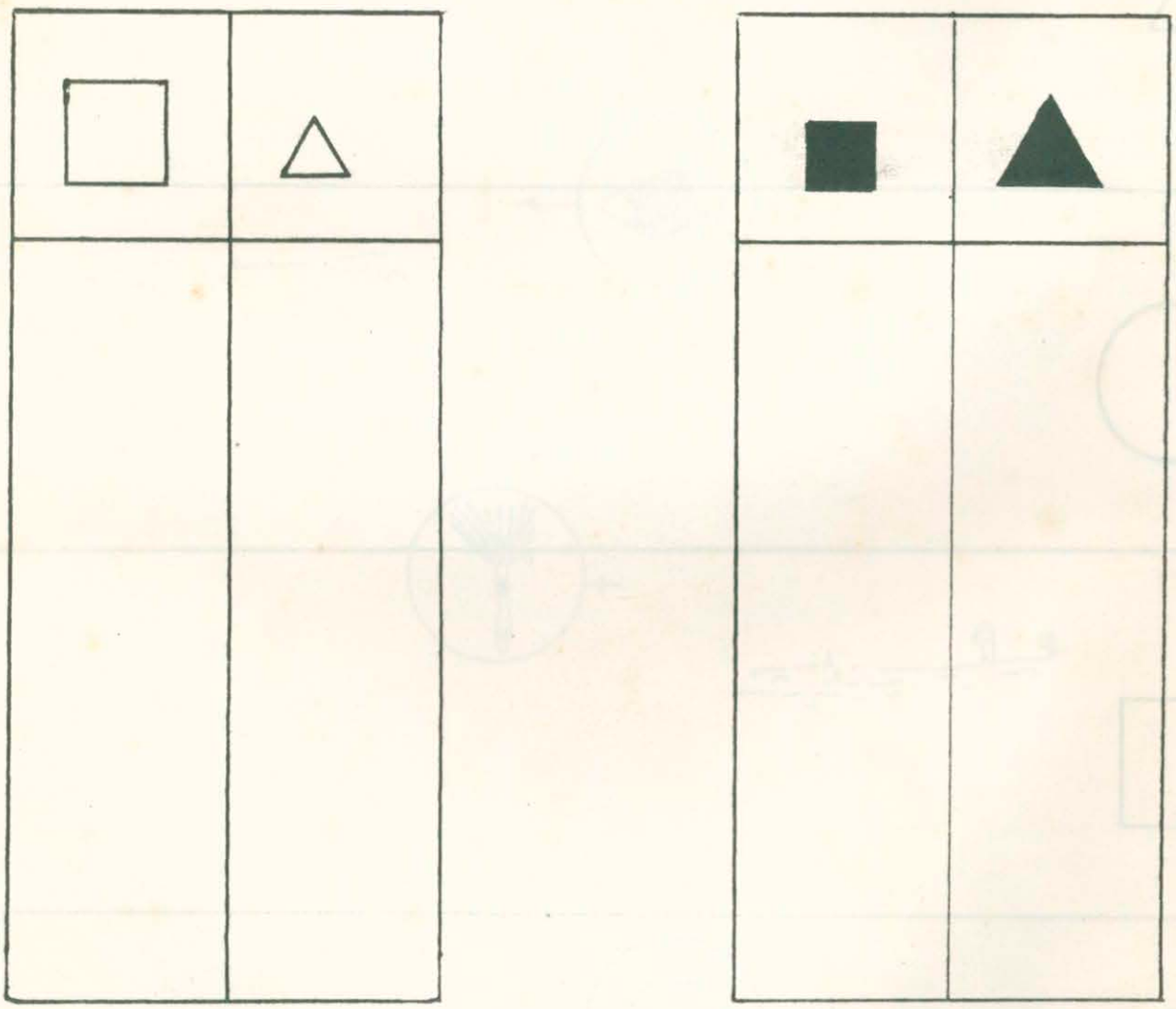

VAMOS JOGAR TROCA!

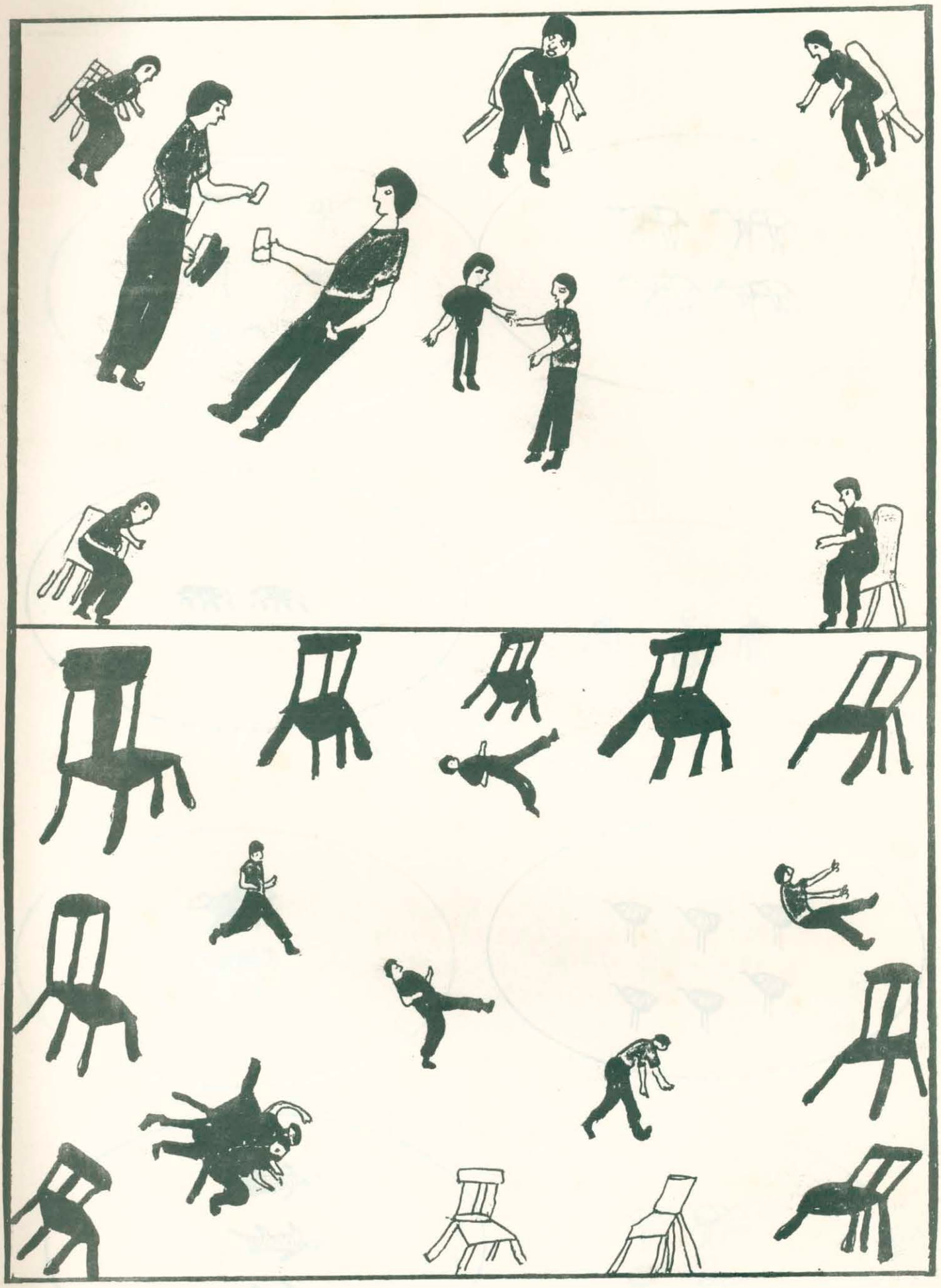

COLORIR ONDE TEM MAIS DESENHOS

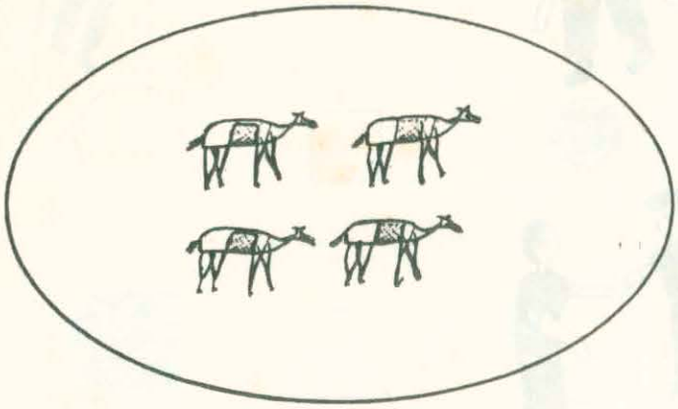

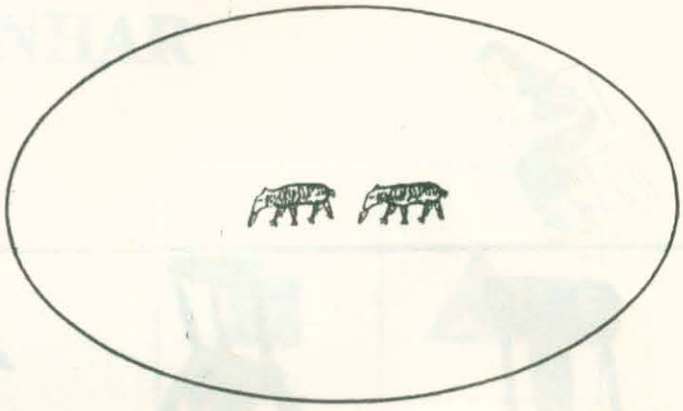

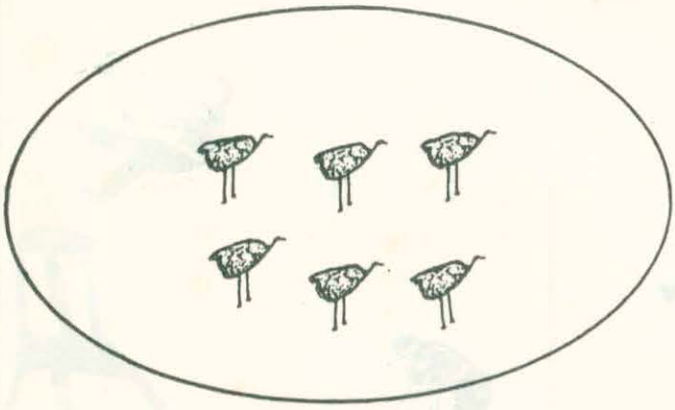

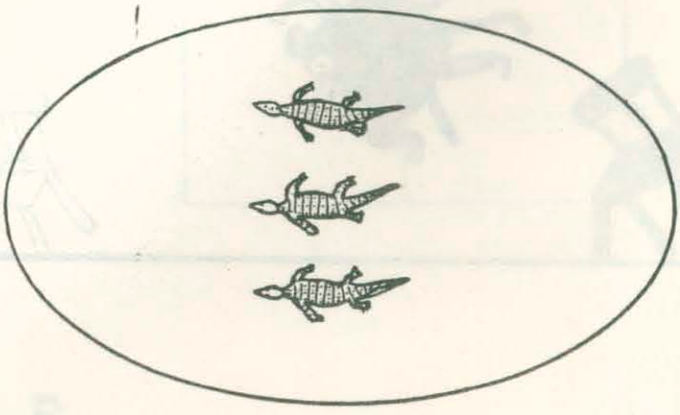

COLORIR ONDE TEM MENOS DESENHOS

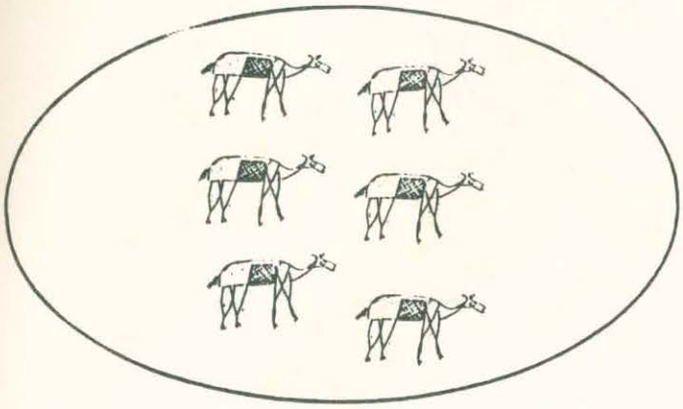

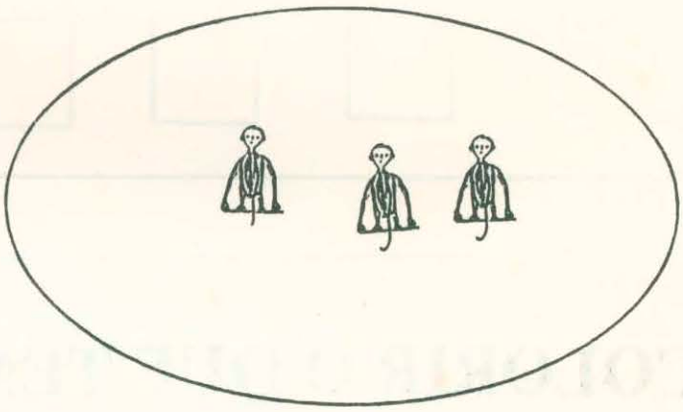

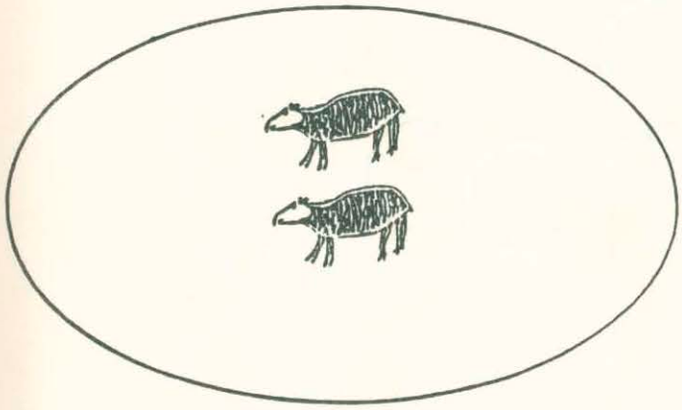

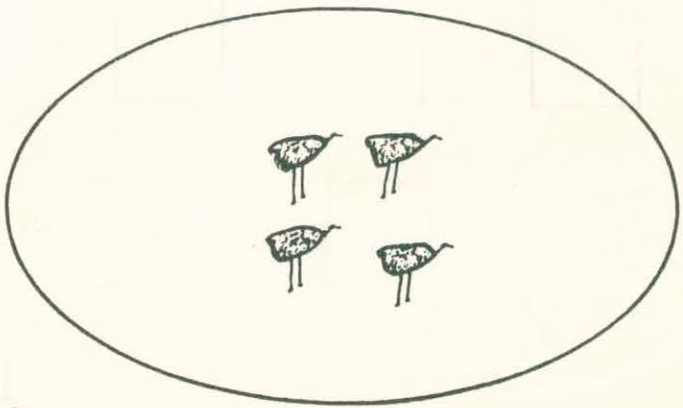

COLORIR O QUE TEM MAIS

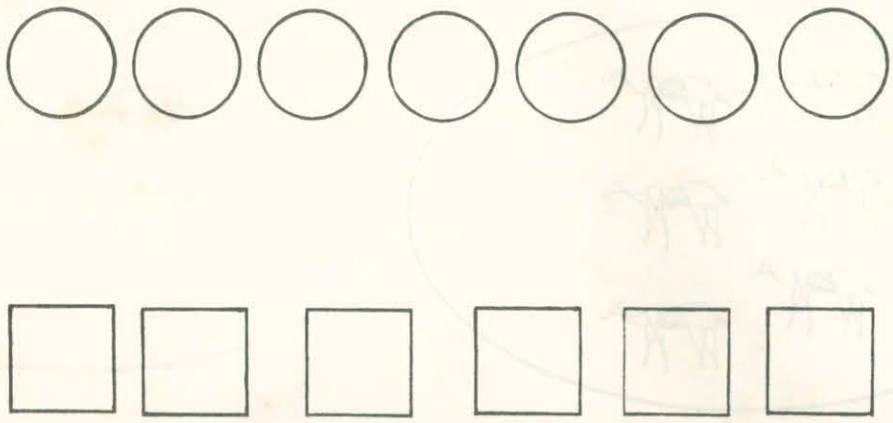

COLORIR O QUE TEM MAIS

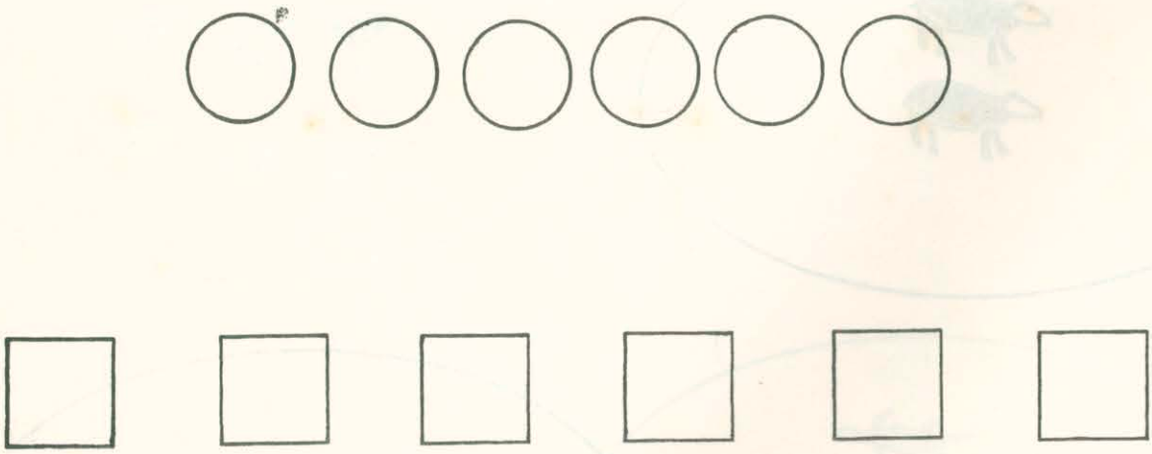

COLORIR O QUE TEM MAIS

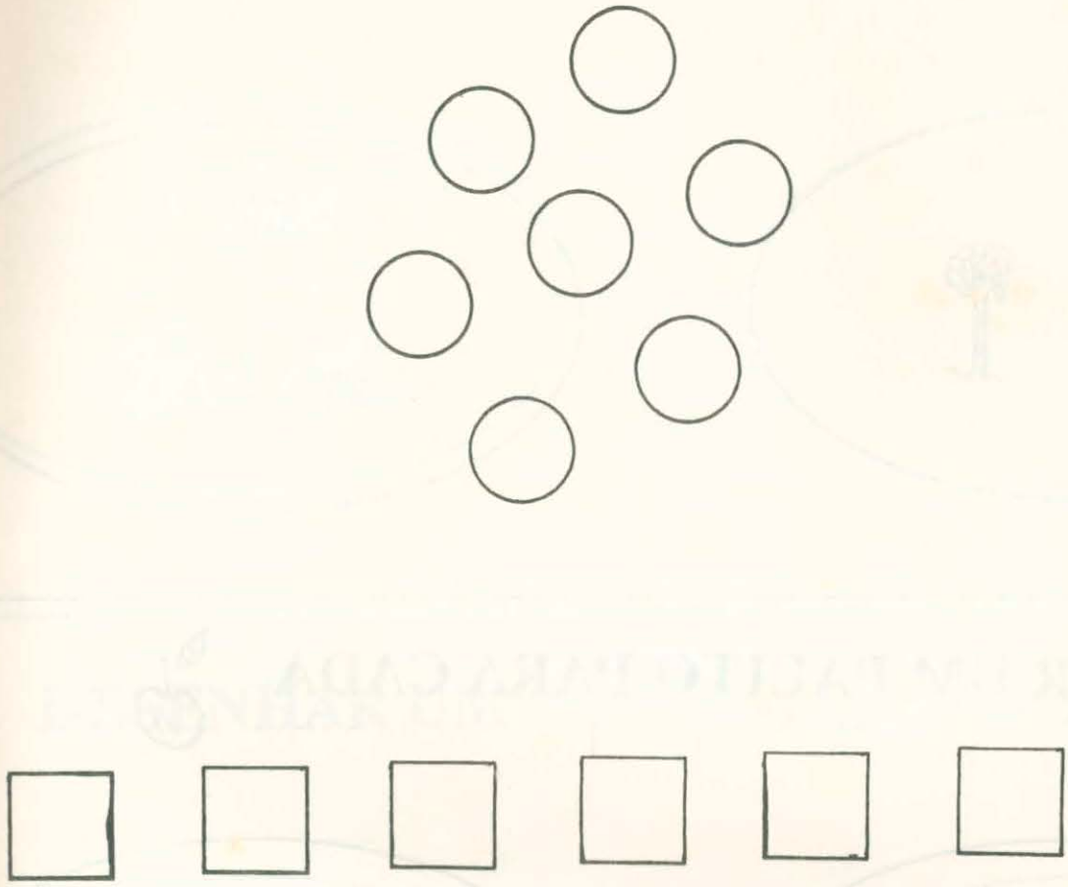

COLORIR O QUE TEM MAIS

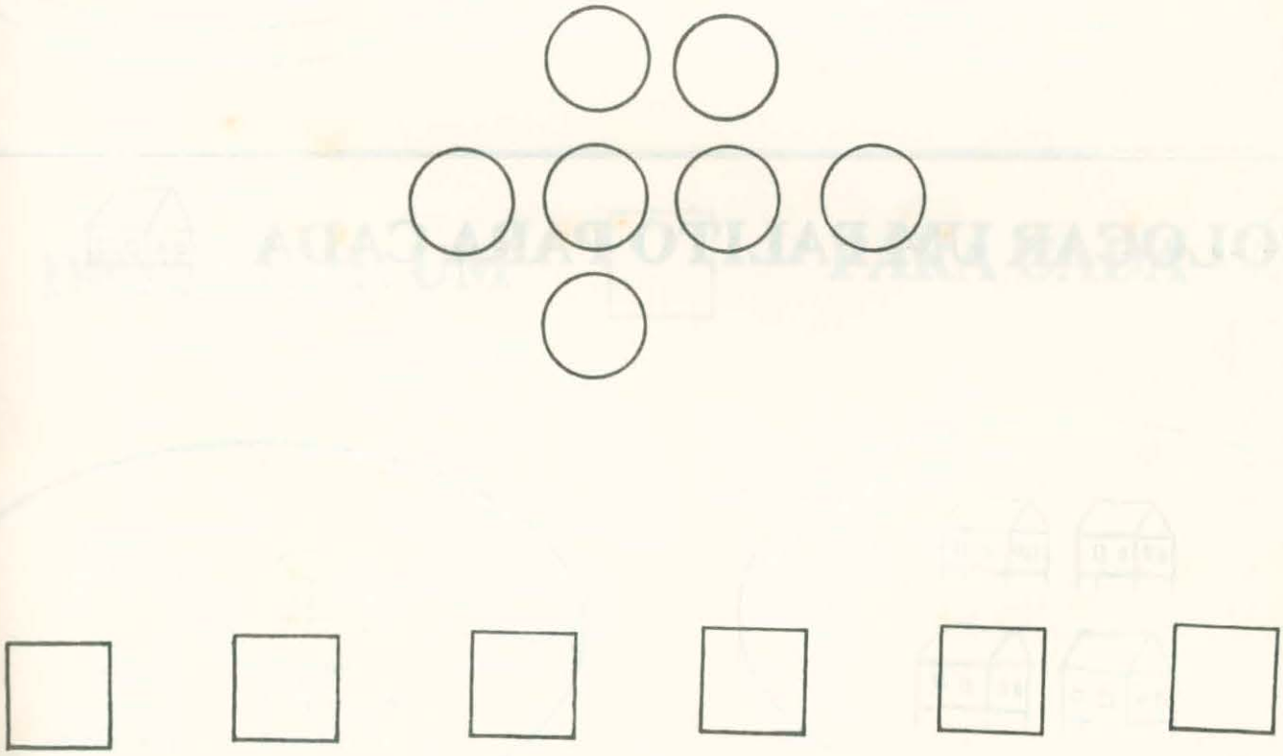

COLOCAR UM PALITO PARA CADA 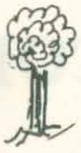

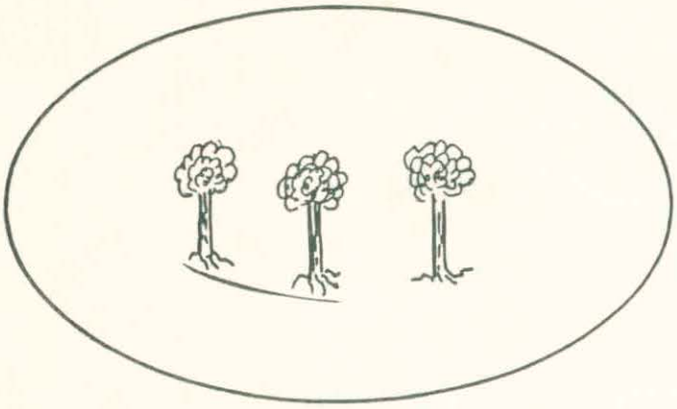

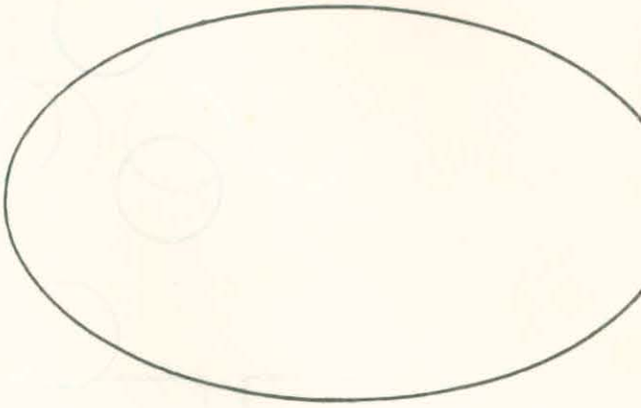

COLOCAR UM PALITO PARA CADA 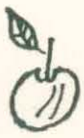

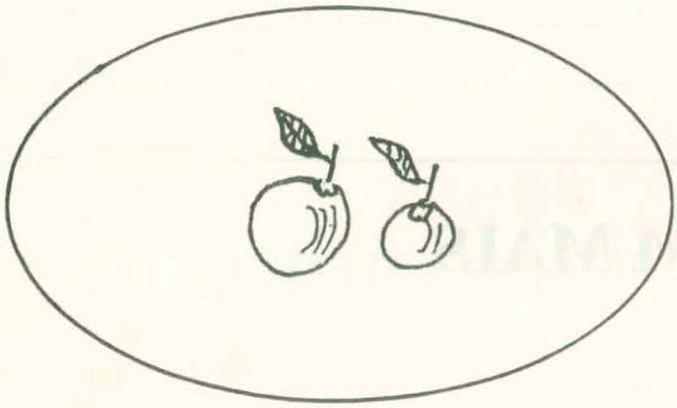

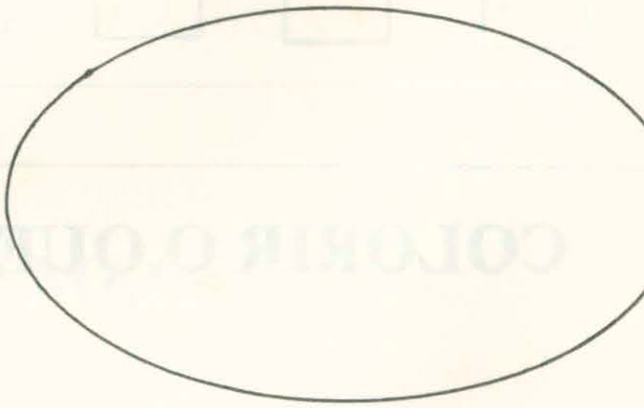

COLOCAR UM PALITO PARA CADA 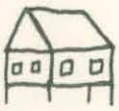

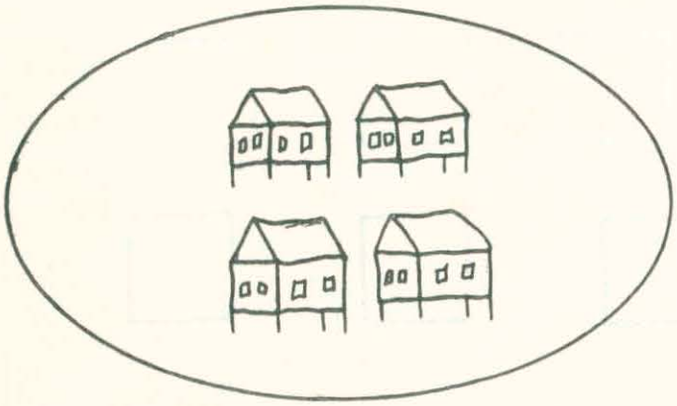

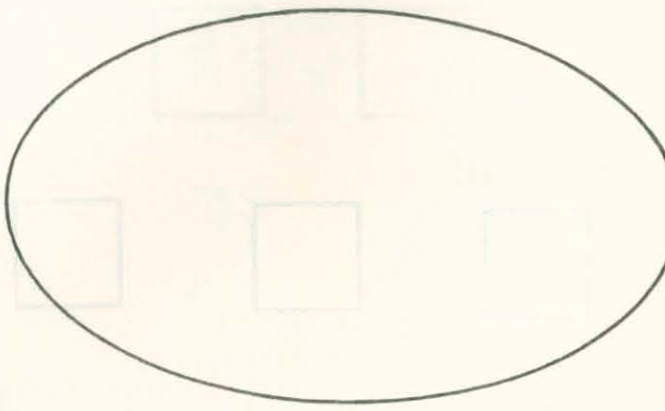

DESENHAR UM ☐ **PARA CADA** 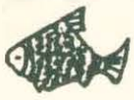

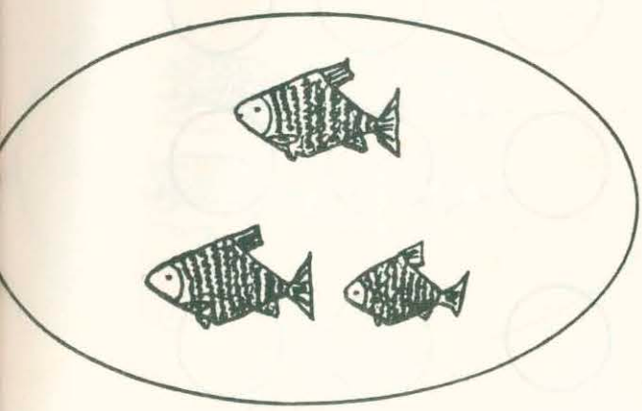

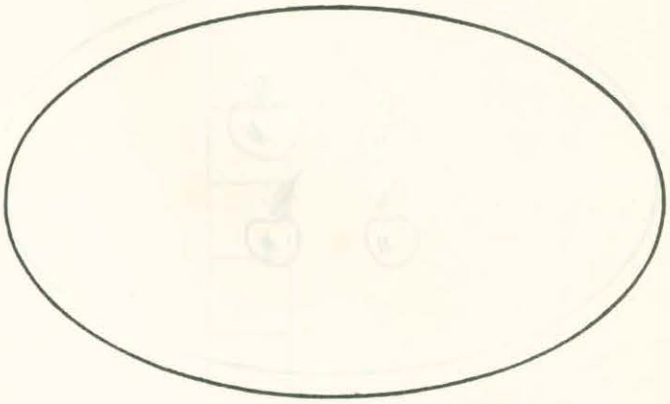

DESENHAR UM ☐ **PARA CADA** 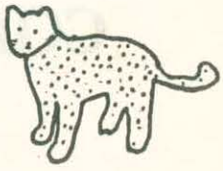

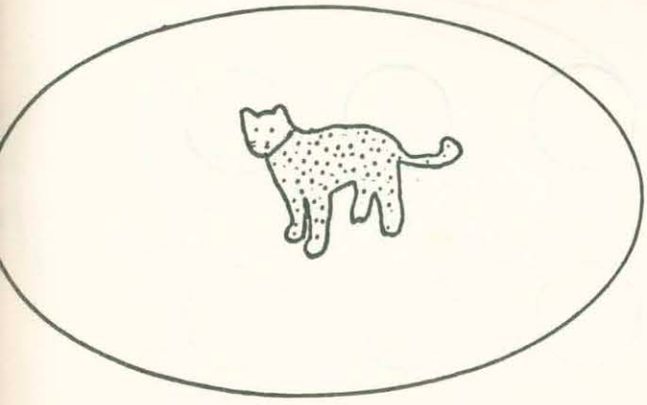

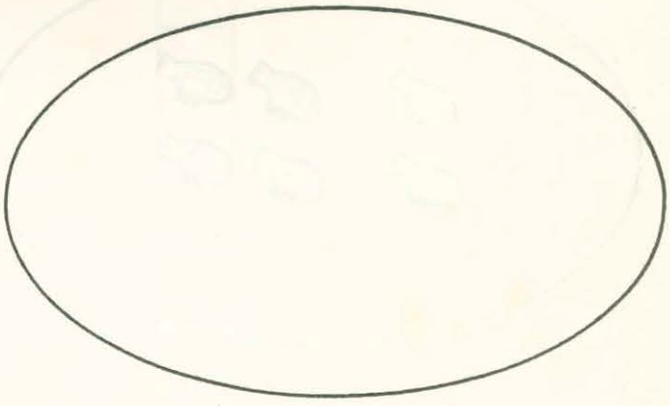

DESENHAR UM ☐ **PARA CADA** 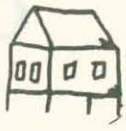

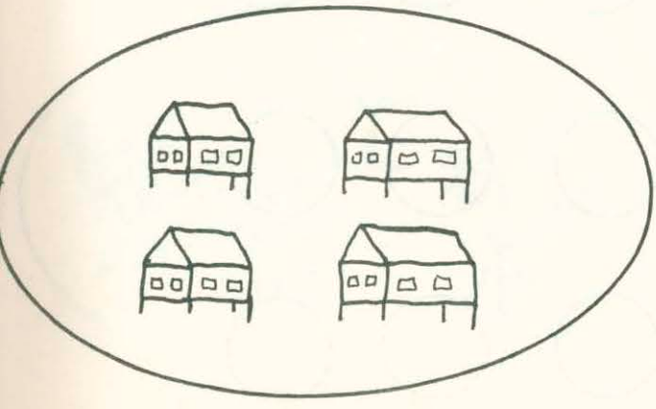

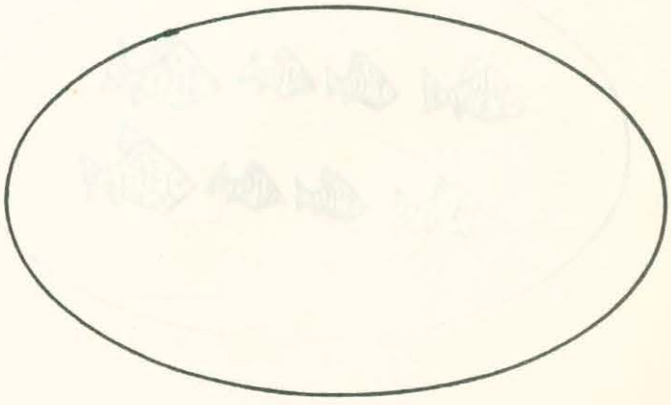

COLORIR UM ◯ **PARA CADA** 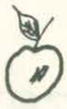

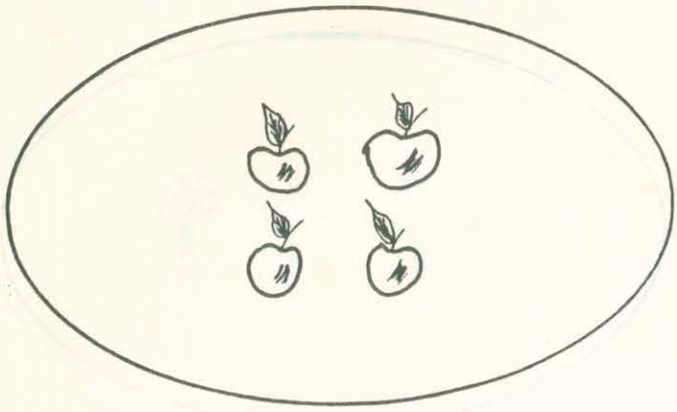

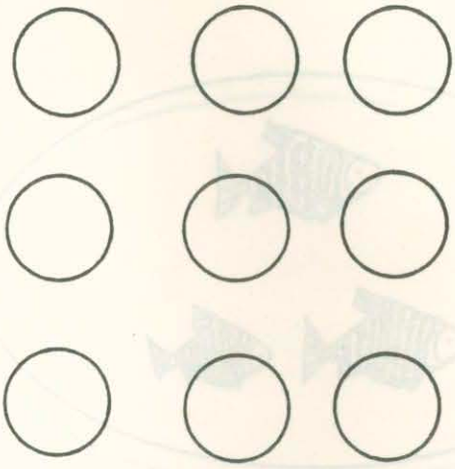

COLORIR UM ◯ **PARA CADA** 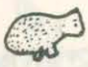

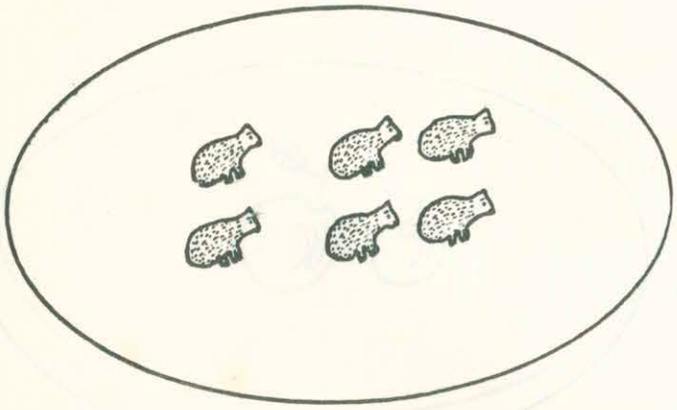

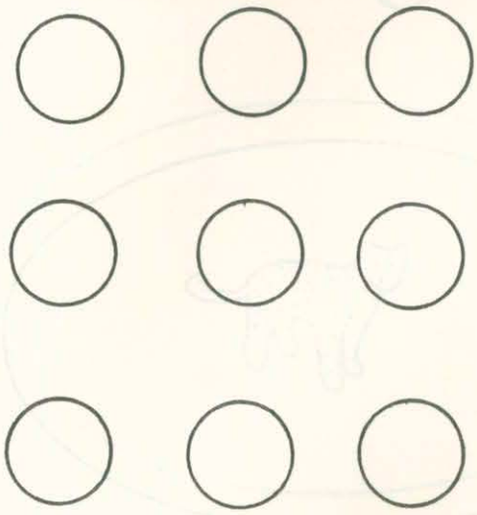

COLORIR UM ◯ **PARA CADA** 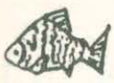

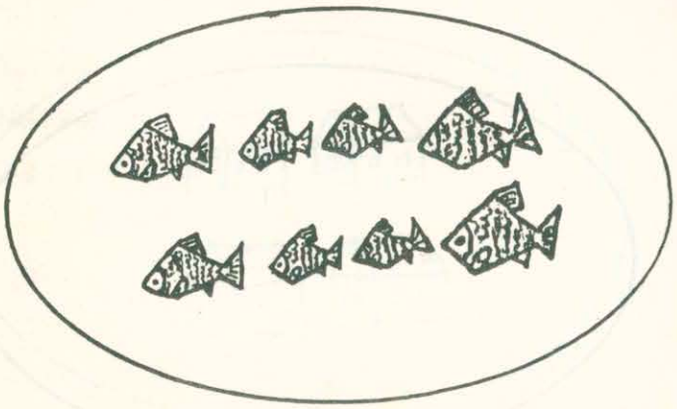

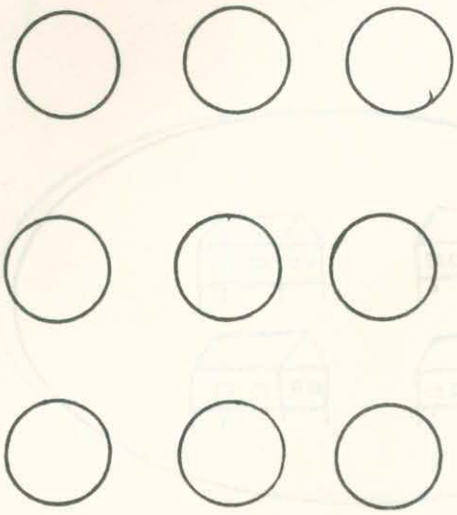

COLORIR UM ☐ **PARA CADA**

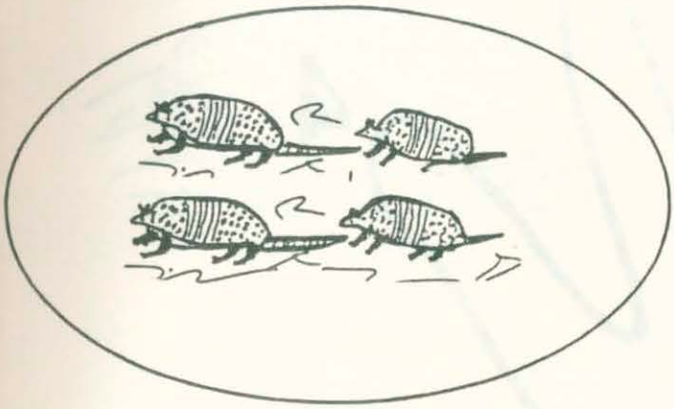

COLORIR UM ☐ **PARA CADA**

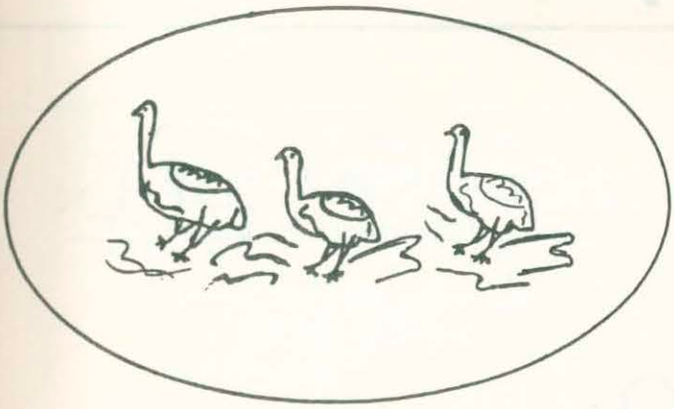

COLORIR UM ☐ **PARA CADA**

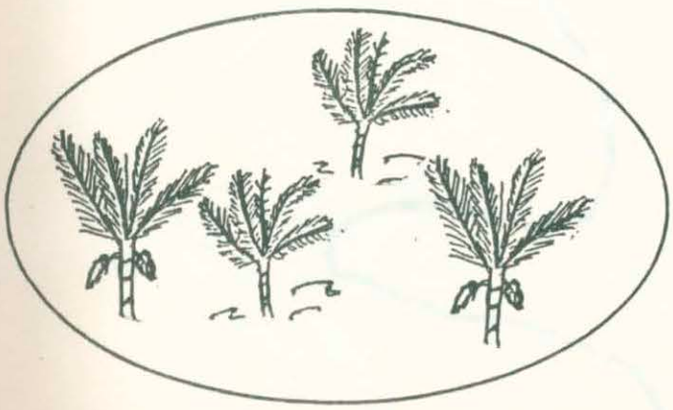

CONTAR OS DEDOS

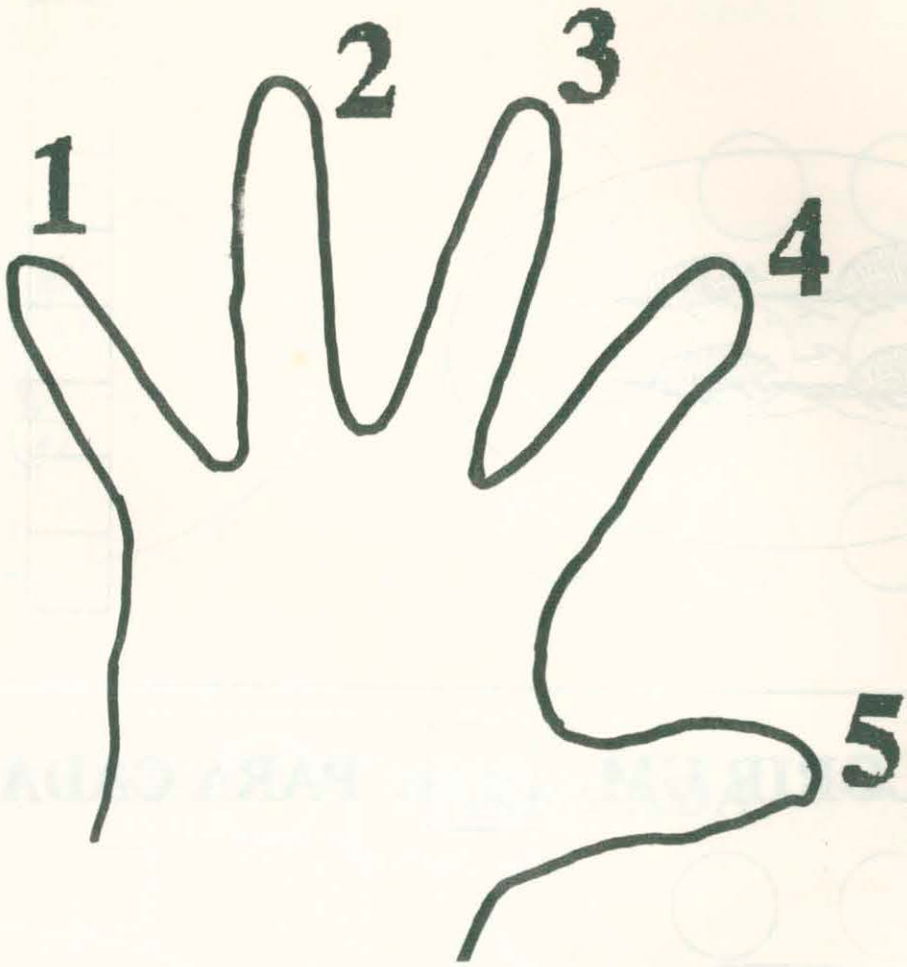

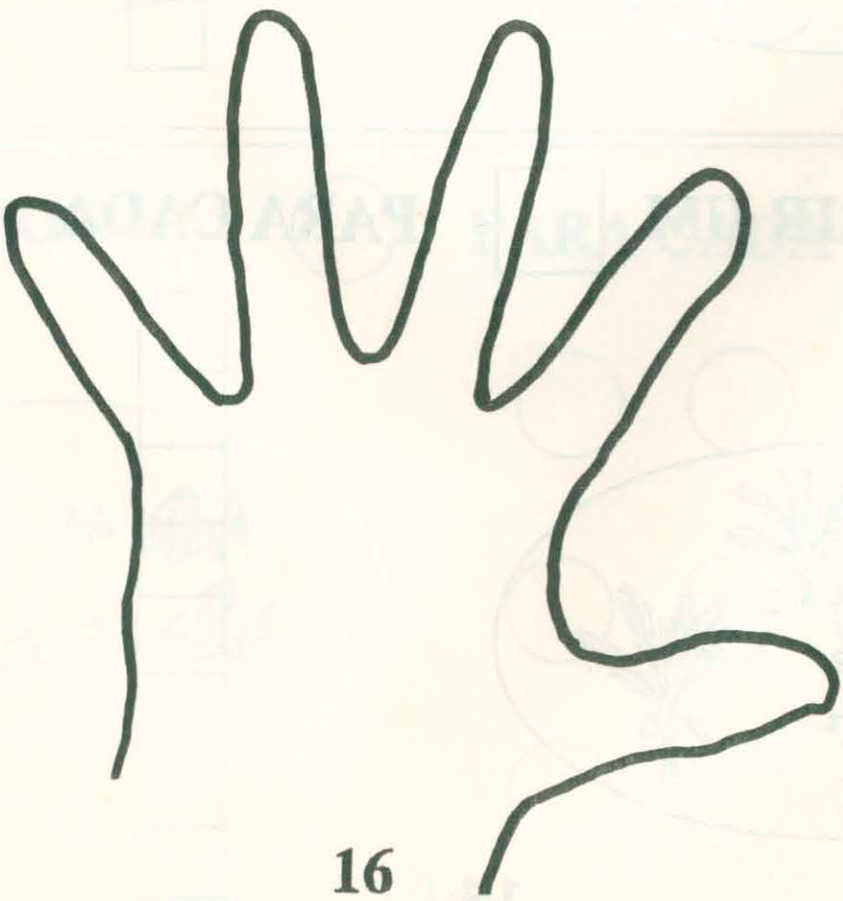

VAMOS CONTAR:

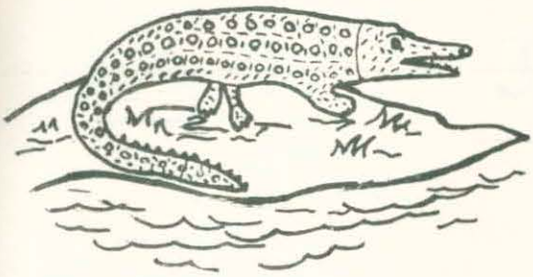

1

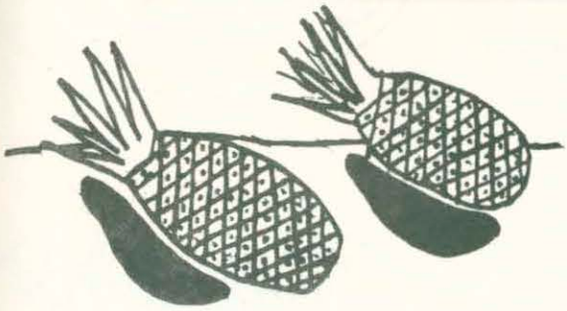

2

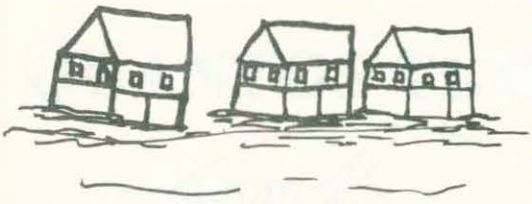

3

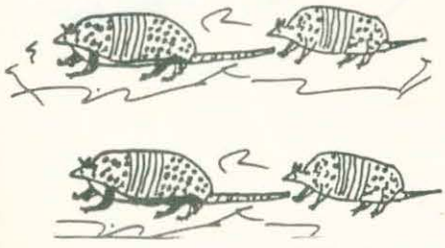

4

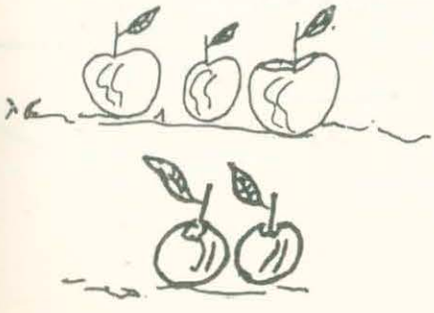

5

ESCREVER OS NÚMEROS

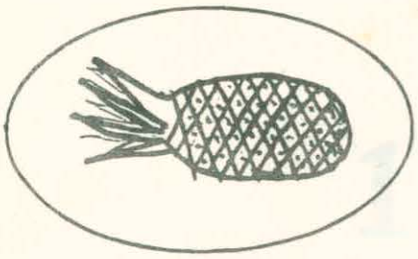

1 _____

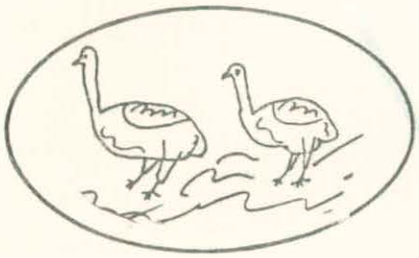

2 _____

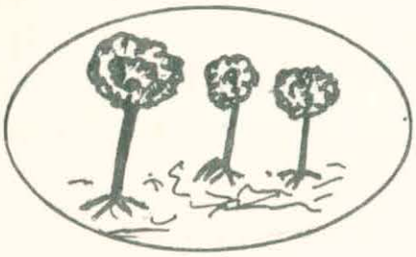

3 _____

QUANTOS TEM?

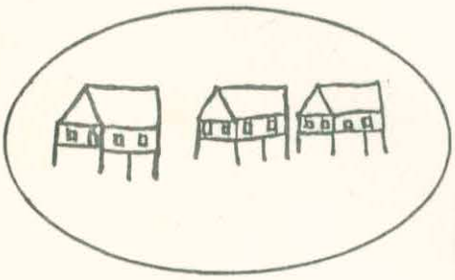

_____

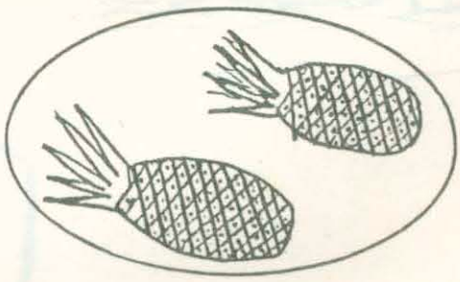

_____

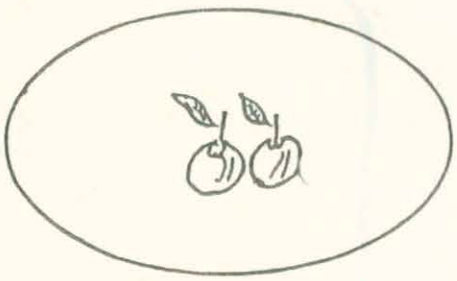

_____

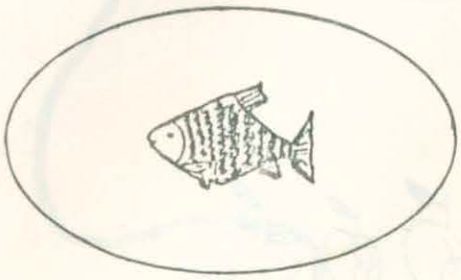

_____

ESCREVER OS NÚMEROS

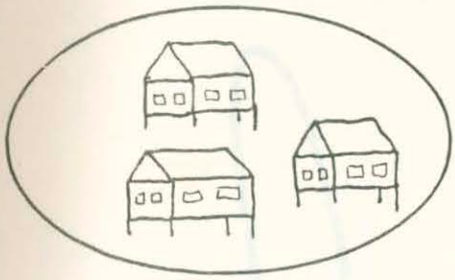

3 _____

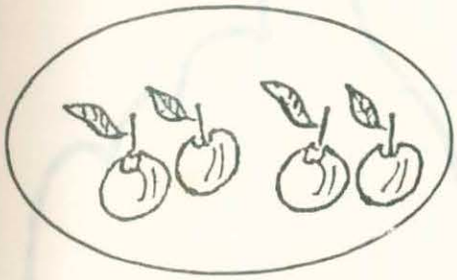

4 _____

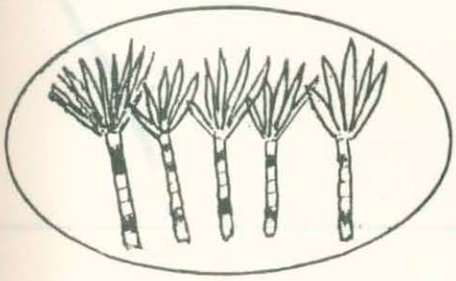

5 _____

QUANTOS TEM?

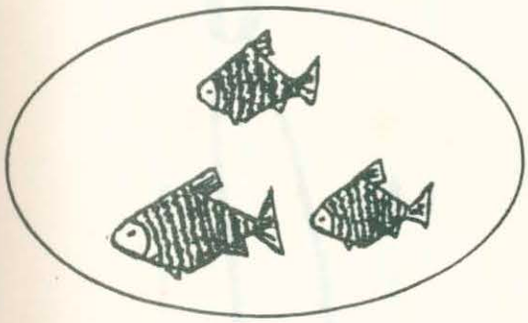

_____

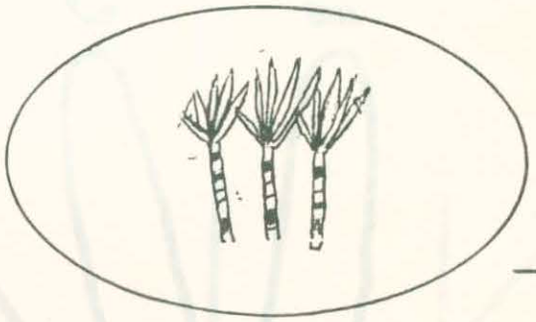

_____

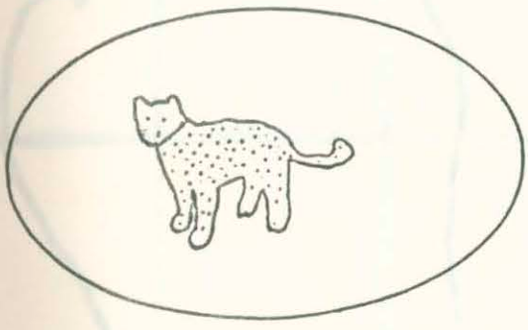

_____

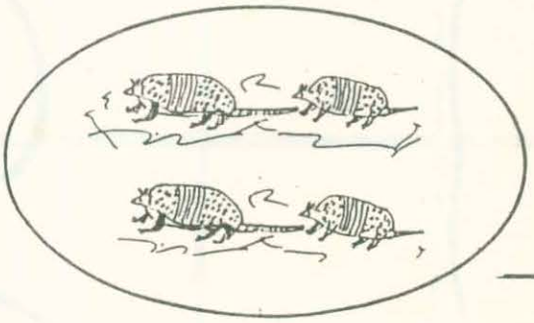

_____

VAMOS CONTAR

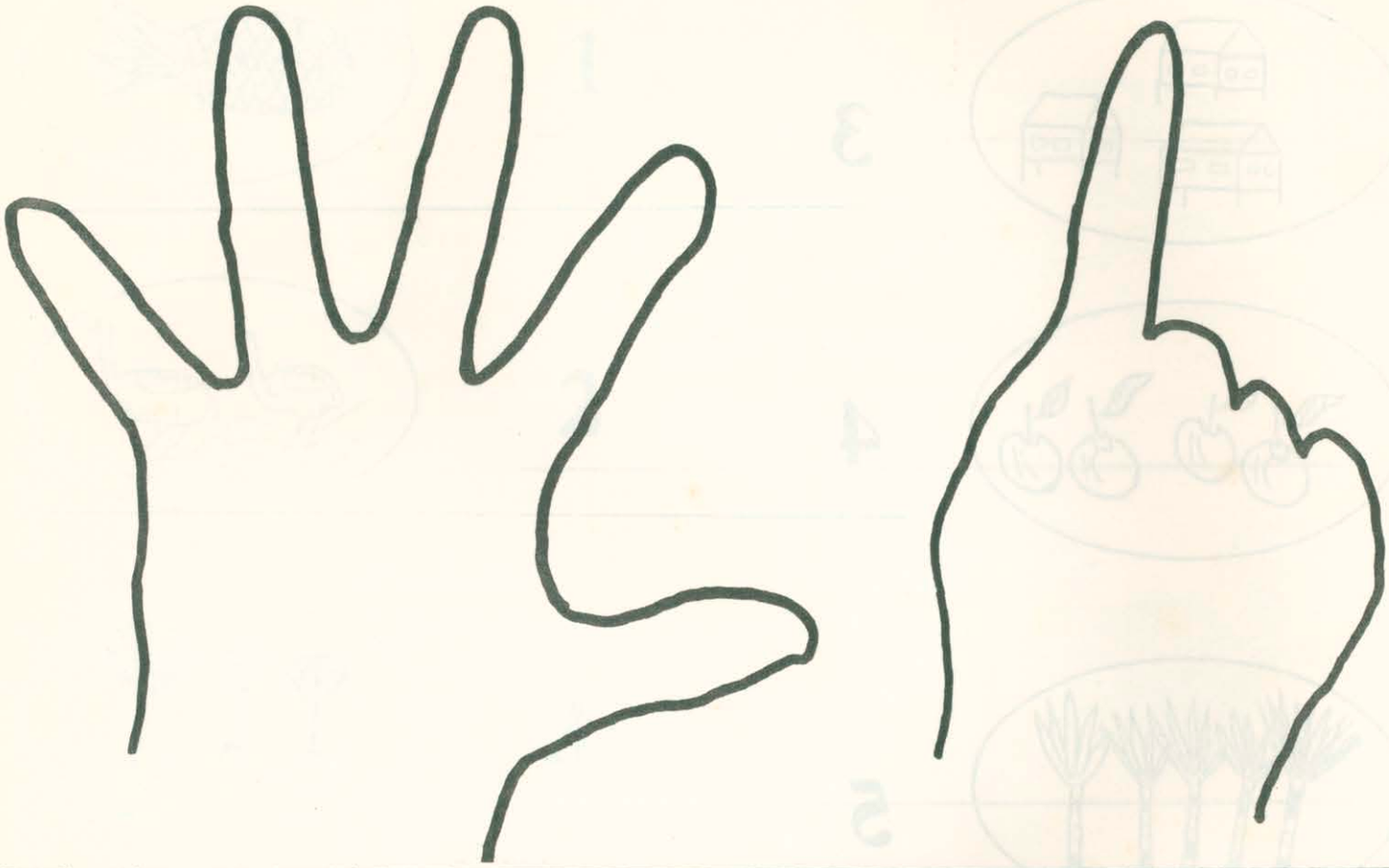

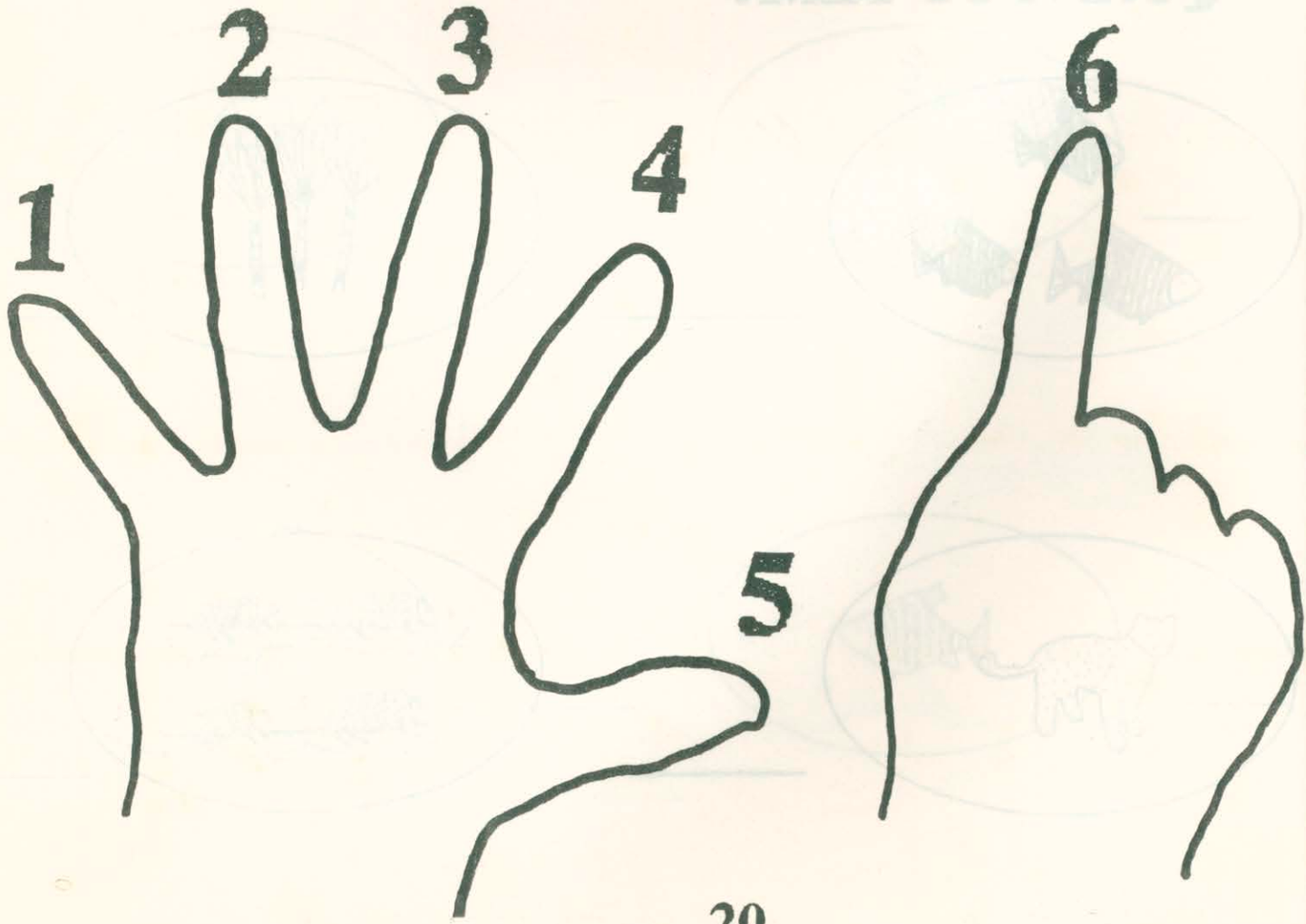

VAMOS JOGAR O JOGO DA VELHA

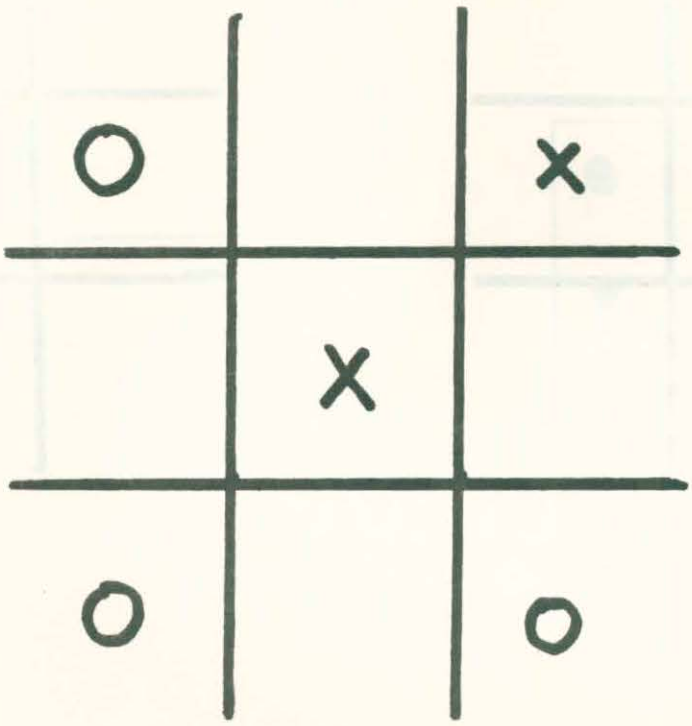

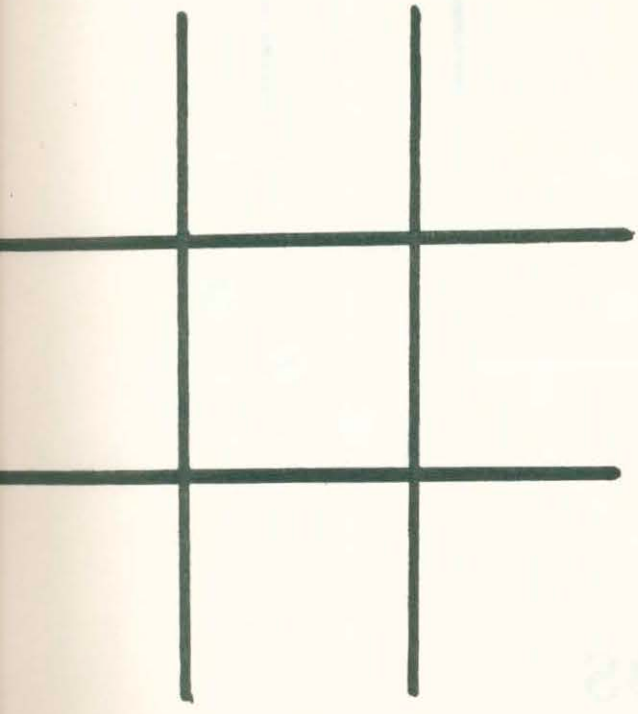

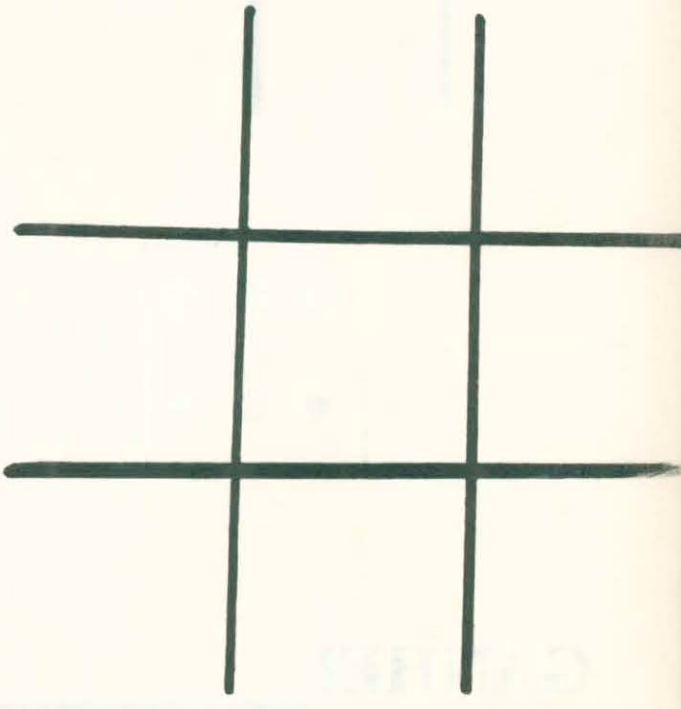

VAMOS JOGAR O JOGO DA VELHA

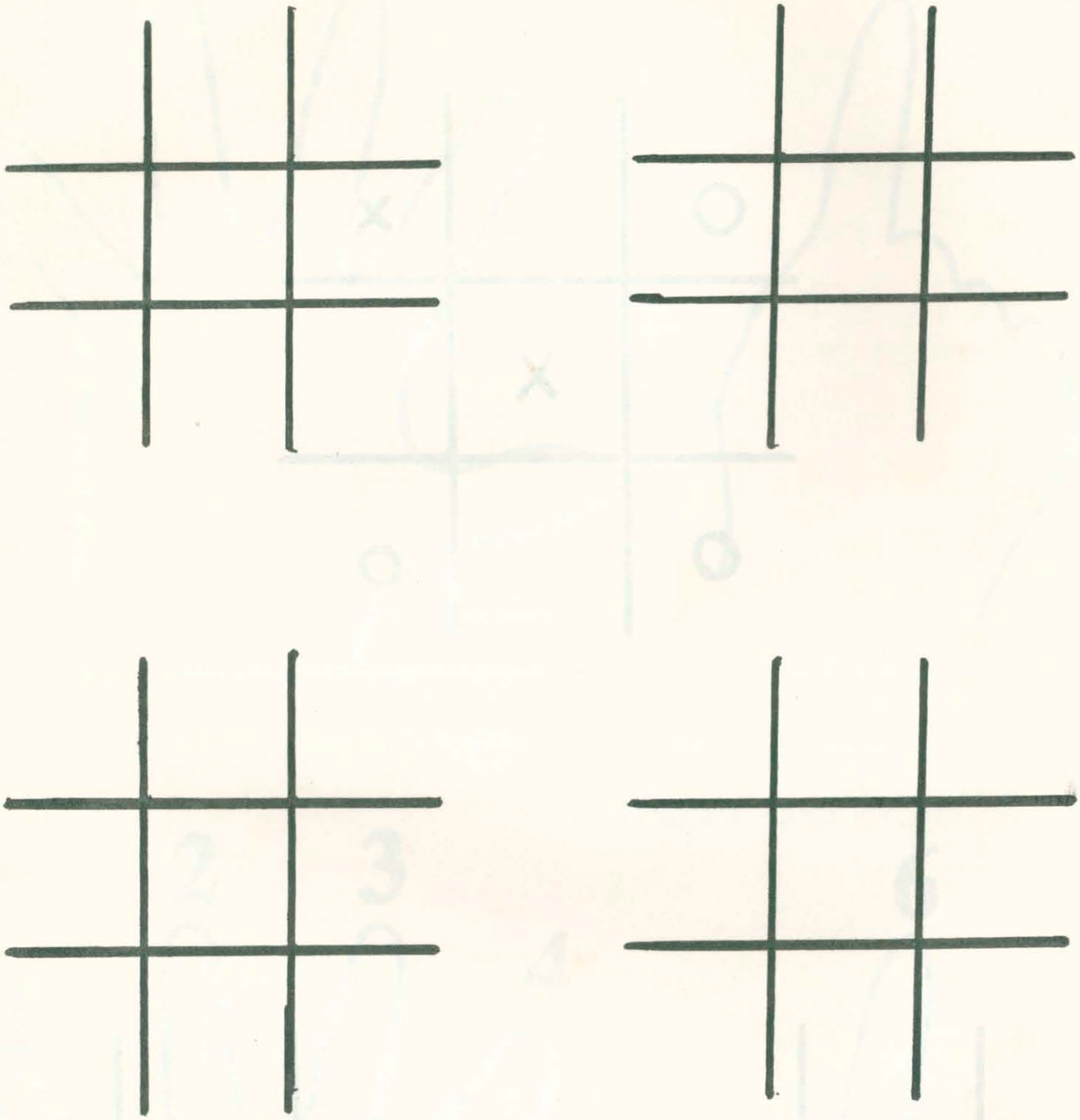

GANHEI_____JOGOS

ESCREVER OS NUMEROS

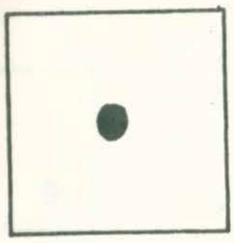

_____

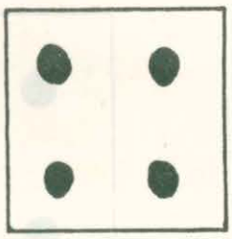

_____

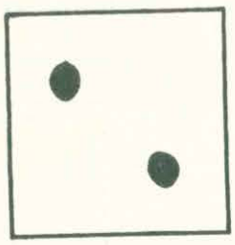

_____

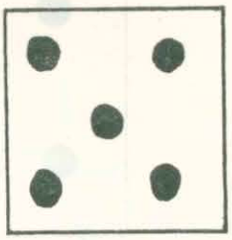

_____

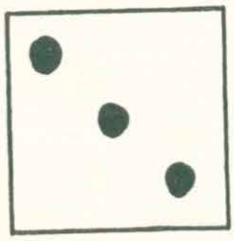

_____

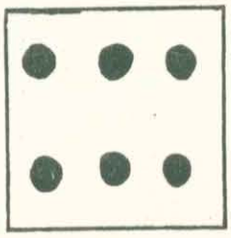

_____

VAMOS FAZER UM DADO PARA JOGAR.

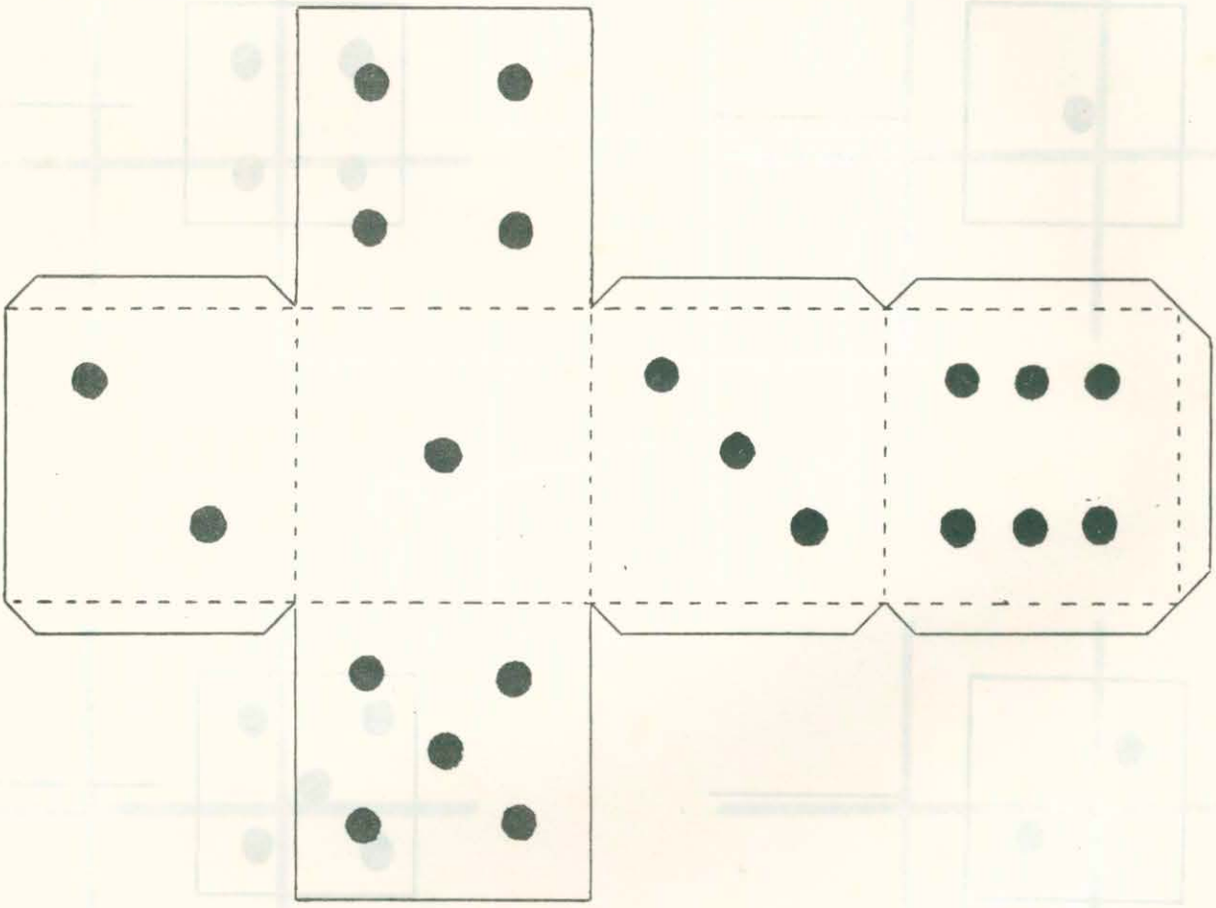

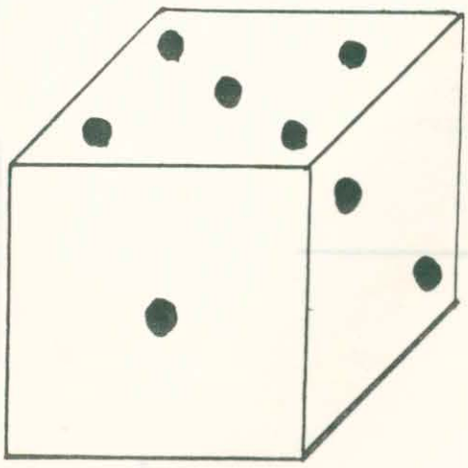

VAMOS JOGAR DADO

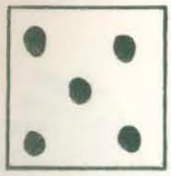

5

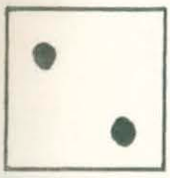

2

DADO	PONTOS

VAMOS CANTAR:

1, 2 feijão com arroz

3, 4 feijão no prato

1, 2, 3 olha nós aqui outra vez

1, 2, 3, 4 olha a boca do macaco

1, 2, 3, 4, 5

1, 2, 3, 4, 5, 6

RESPONDA:

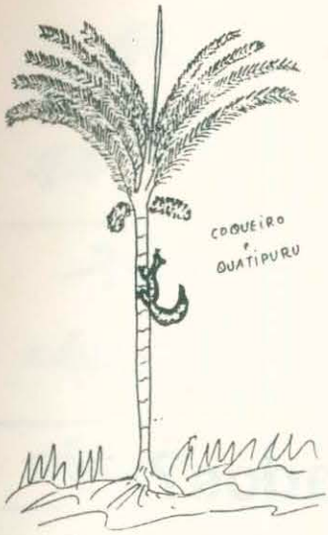

quantos passarinhos estão na árvore?

_____

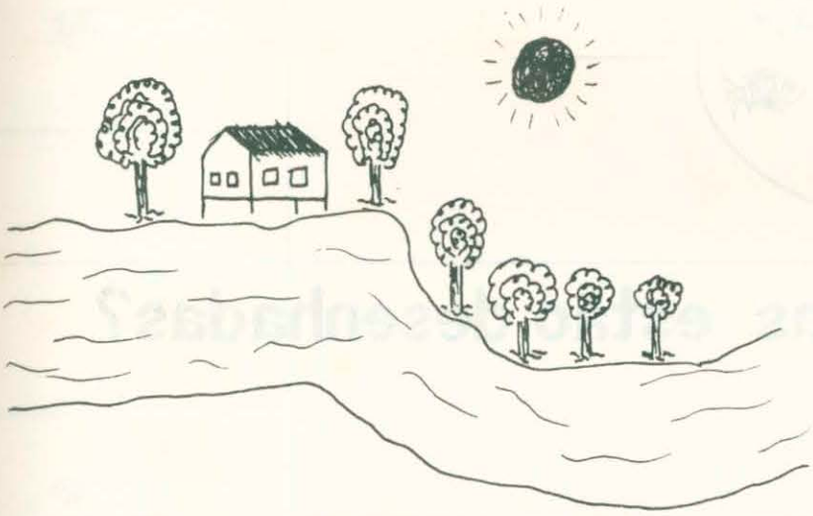

quantos peixes estão desenhados no rio?

_____

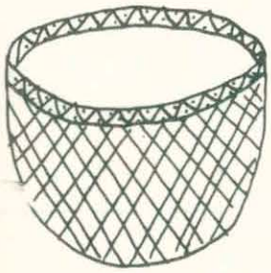

quantas bananas no cesto?

_____

0 ◯ ◯

RESPONDA:

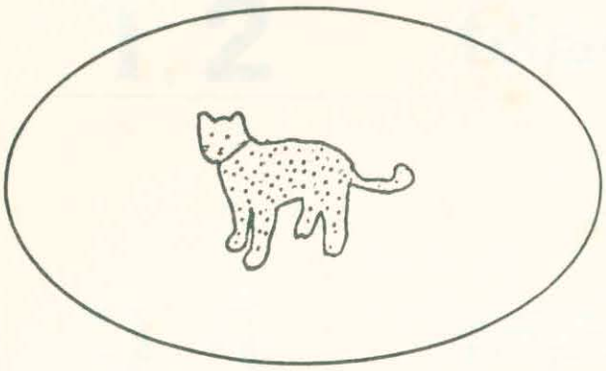

quantos gatos estão desenhados?

_____

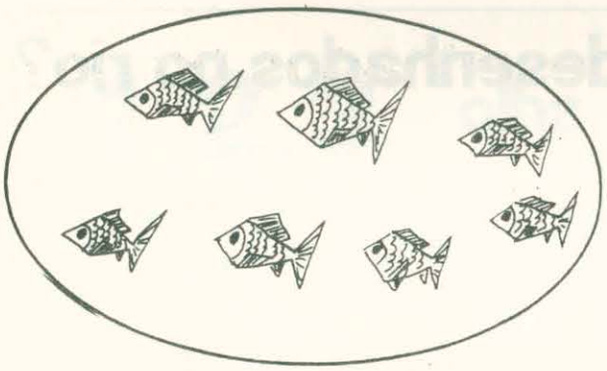

quantos peixes estão desenhados?

_____

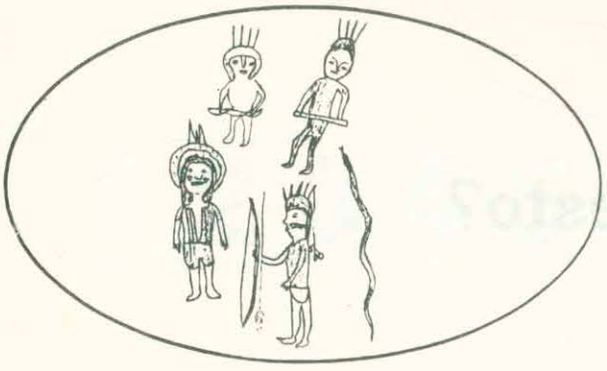

quantas pessoas estão desenhadas?

_____

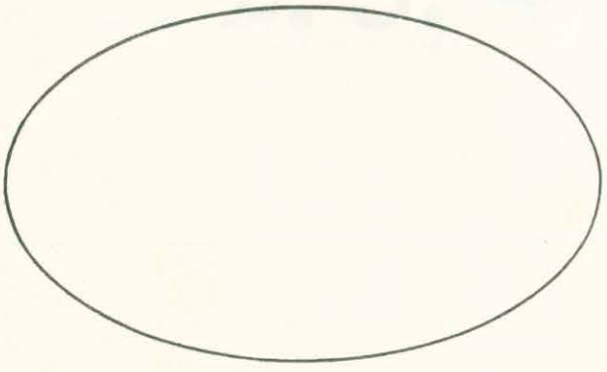

quantas bolas desenhadas?

_____

LIGAR

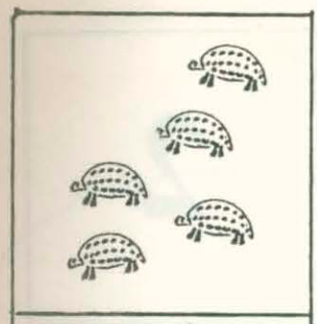

4

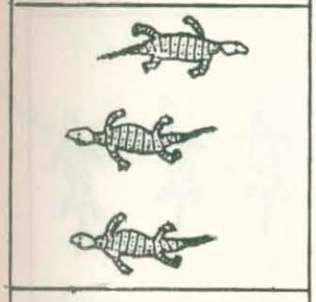

3

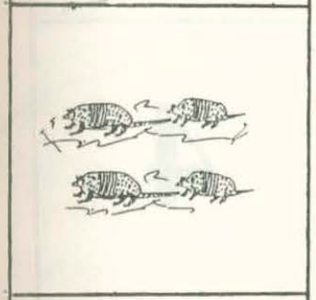

5

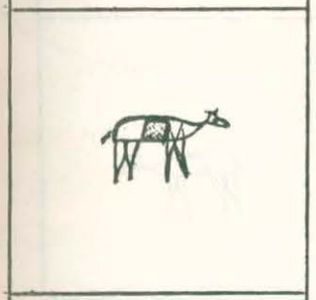

0

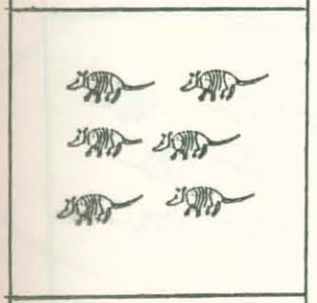

2

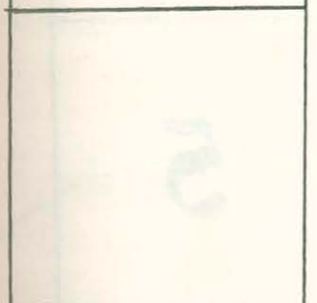

1

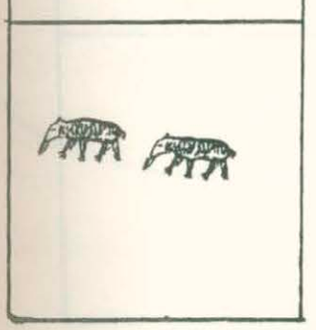

6

LIGAR

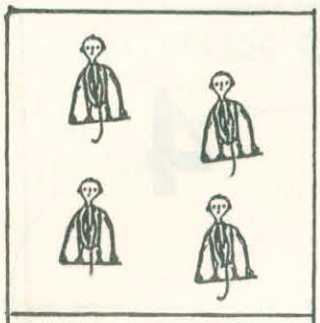

1

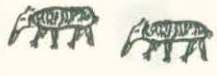

0

3

6

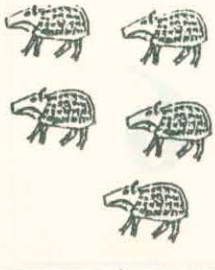

2

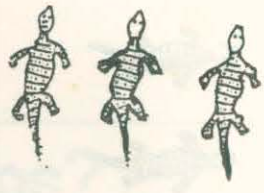

4

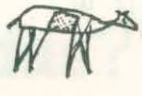

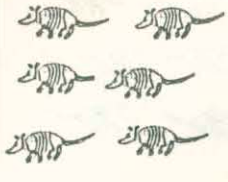

5

DESENHAR

4 ____

3 ____

0 ____

2 ____

6 ____

1 ____

4 ____

5 ____

DESENHAR UM A MAIS

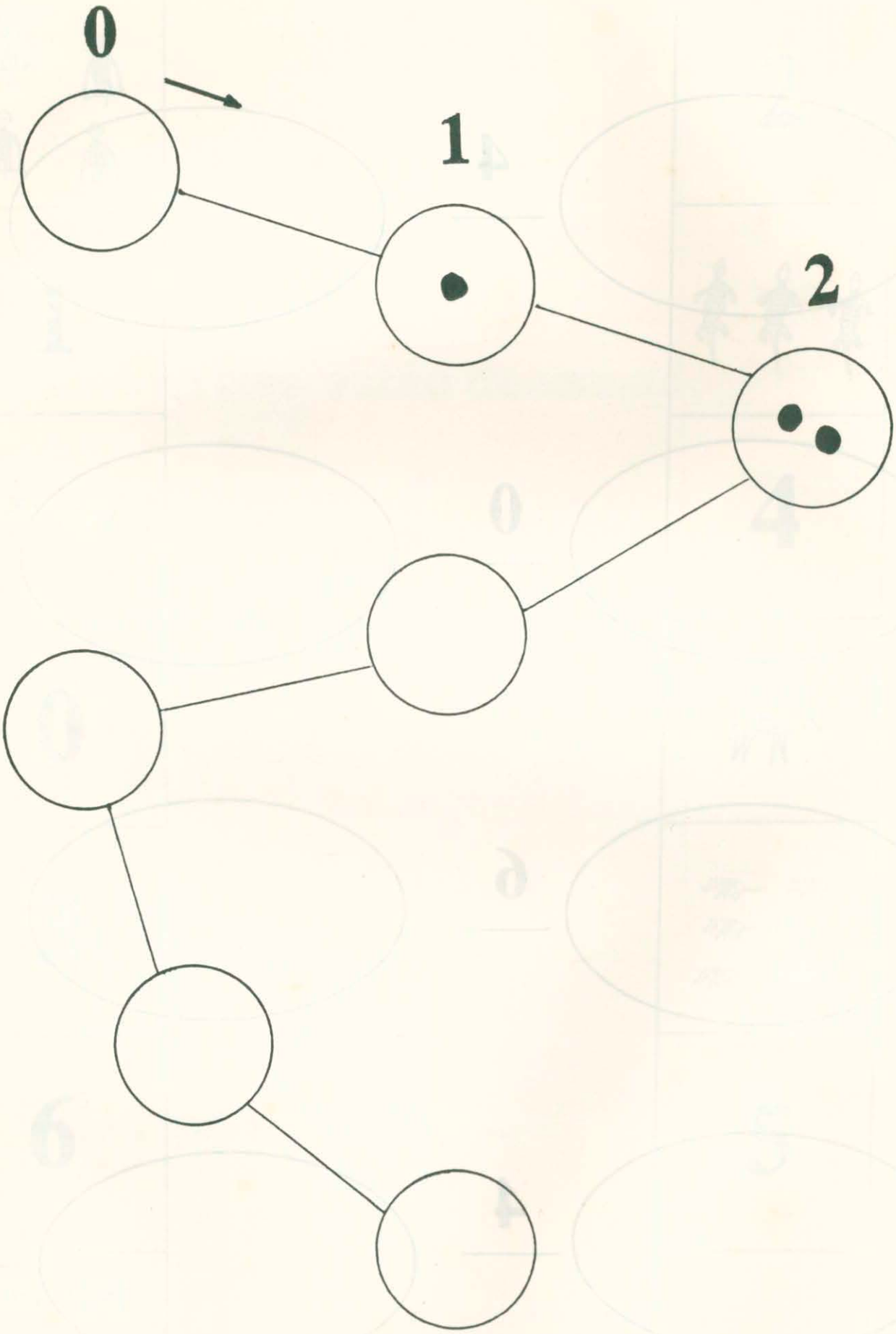

DESENHAR UM A MAIS

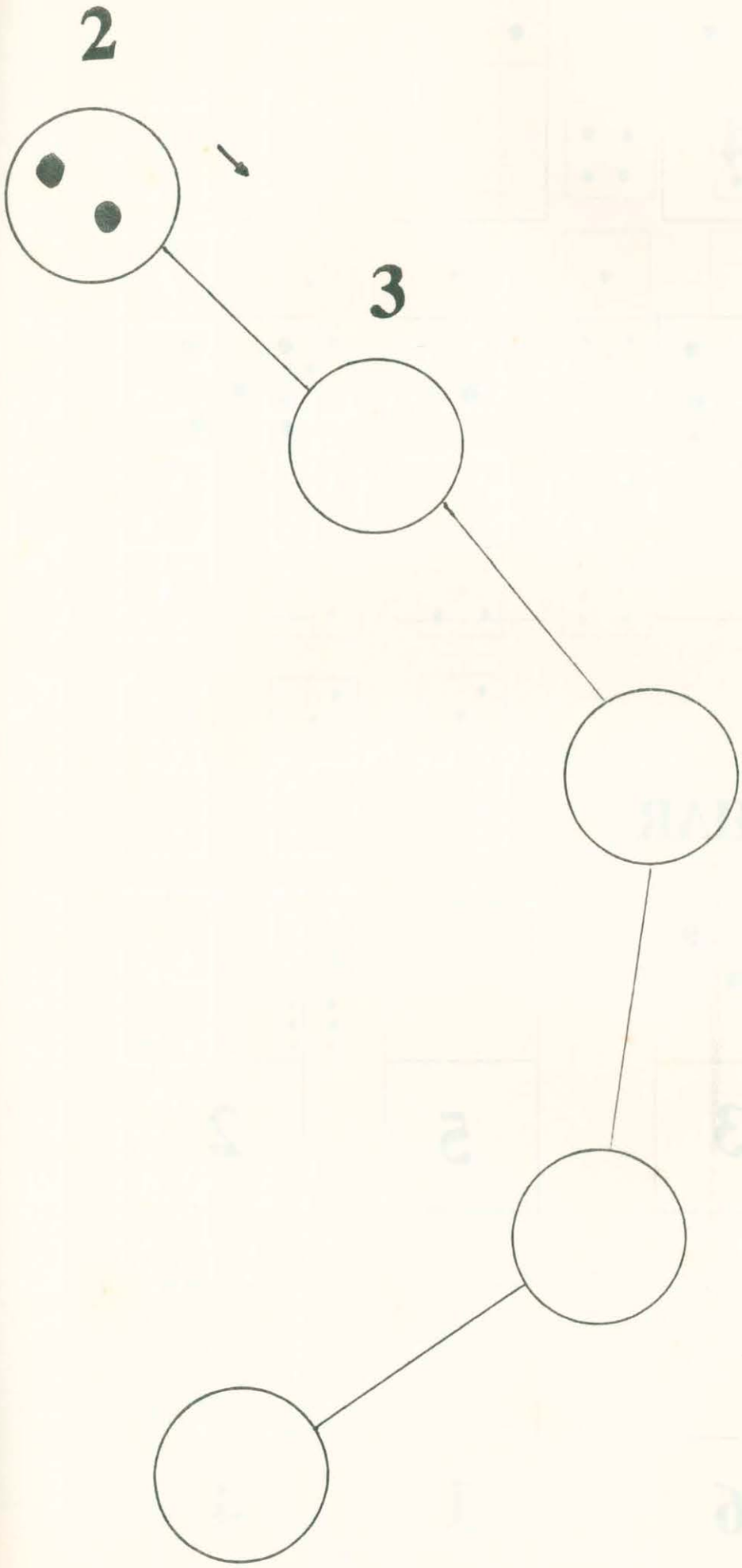

ESCREVER OS NUMEROS

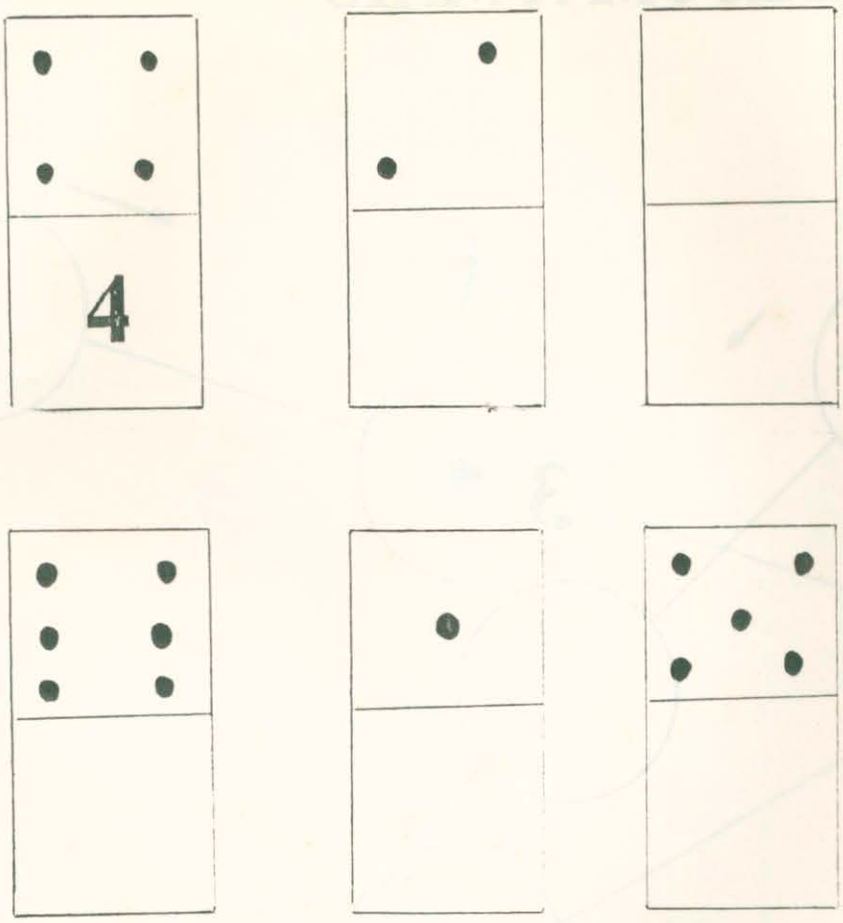

DESENHAR

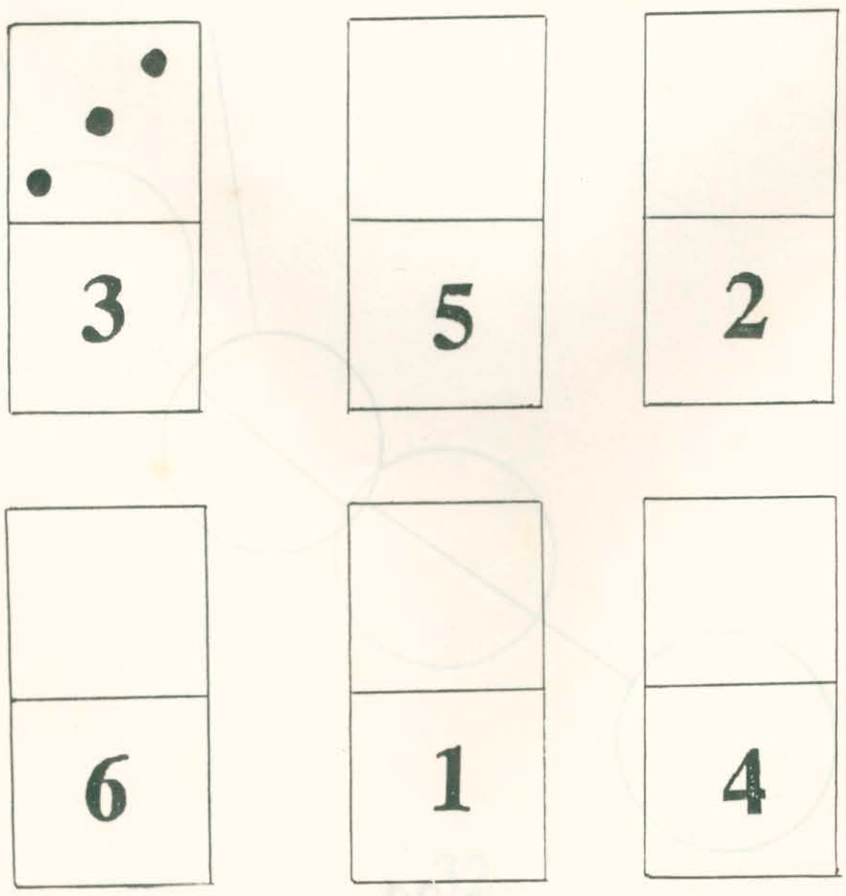

VAMOS JOGAR DOMINÓ !

PEÇAS

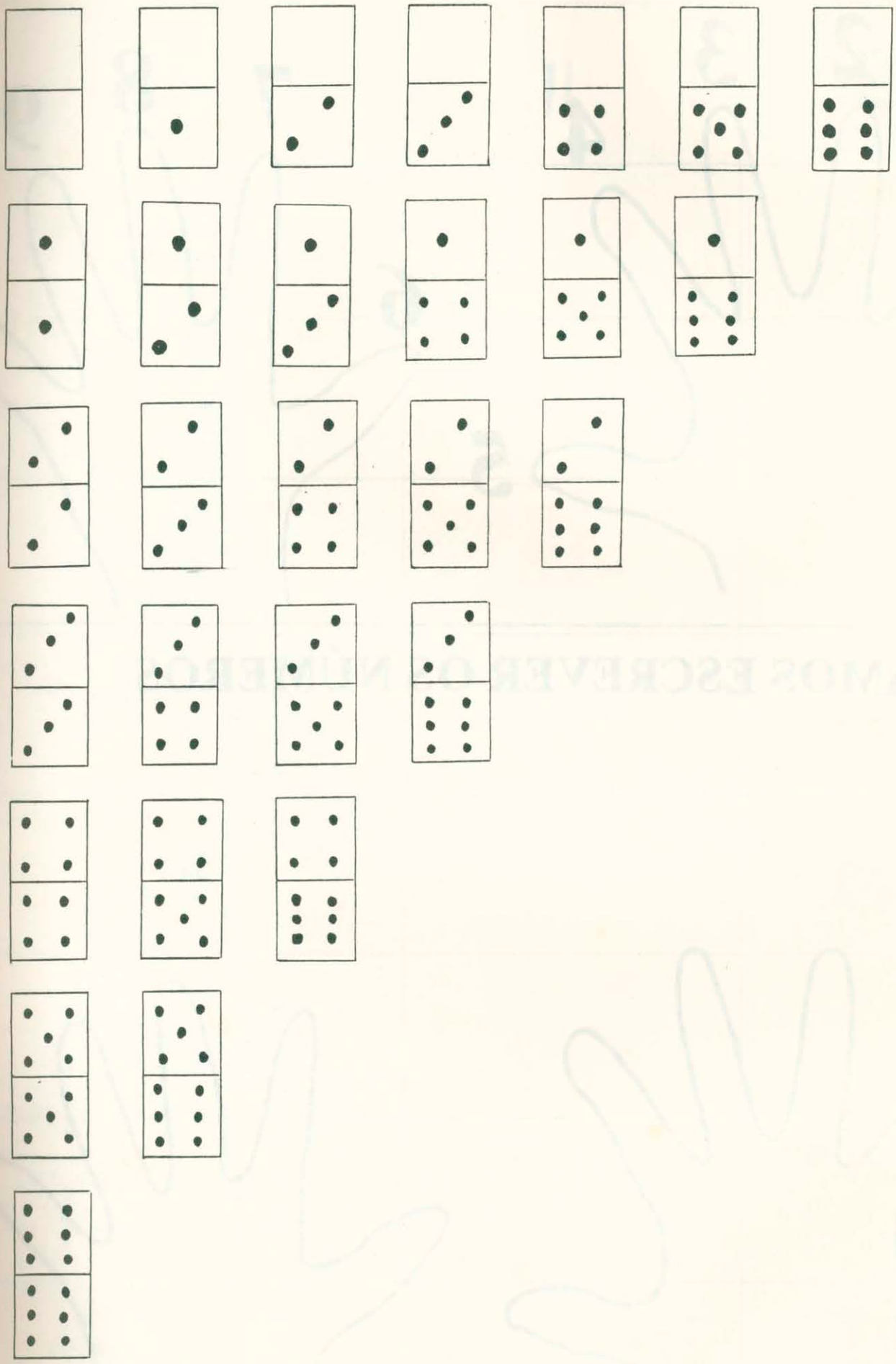

VAMOS CONTAR

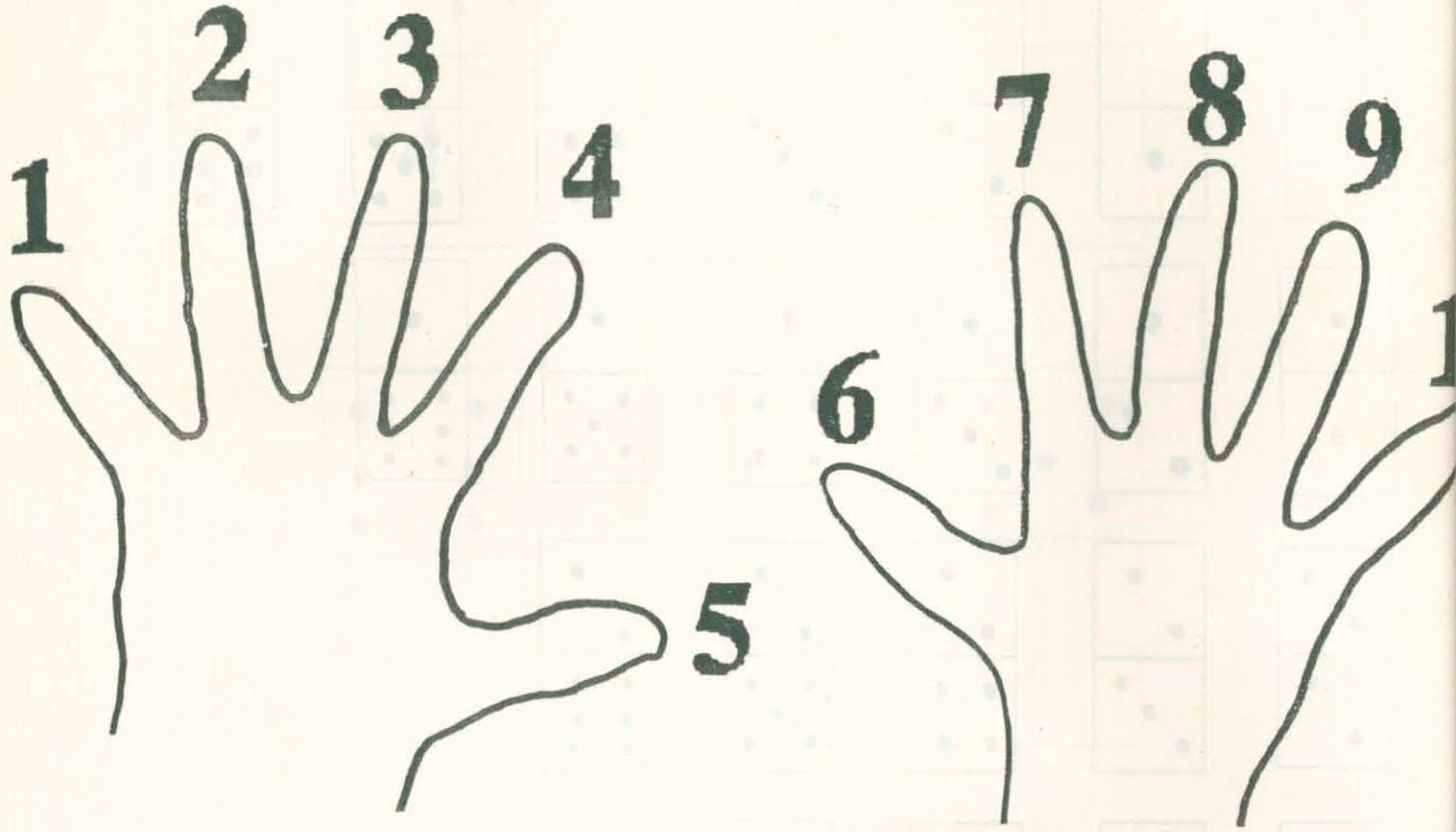

VAMOS ESCREVER OS NÚMEROS

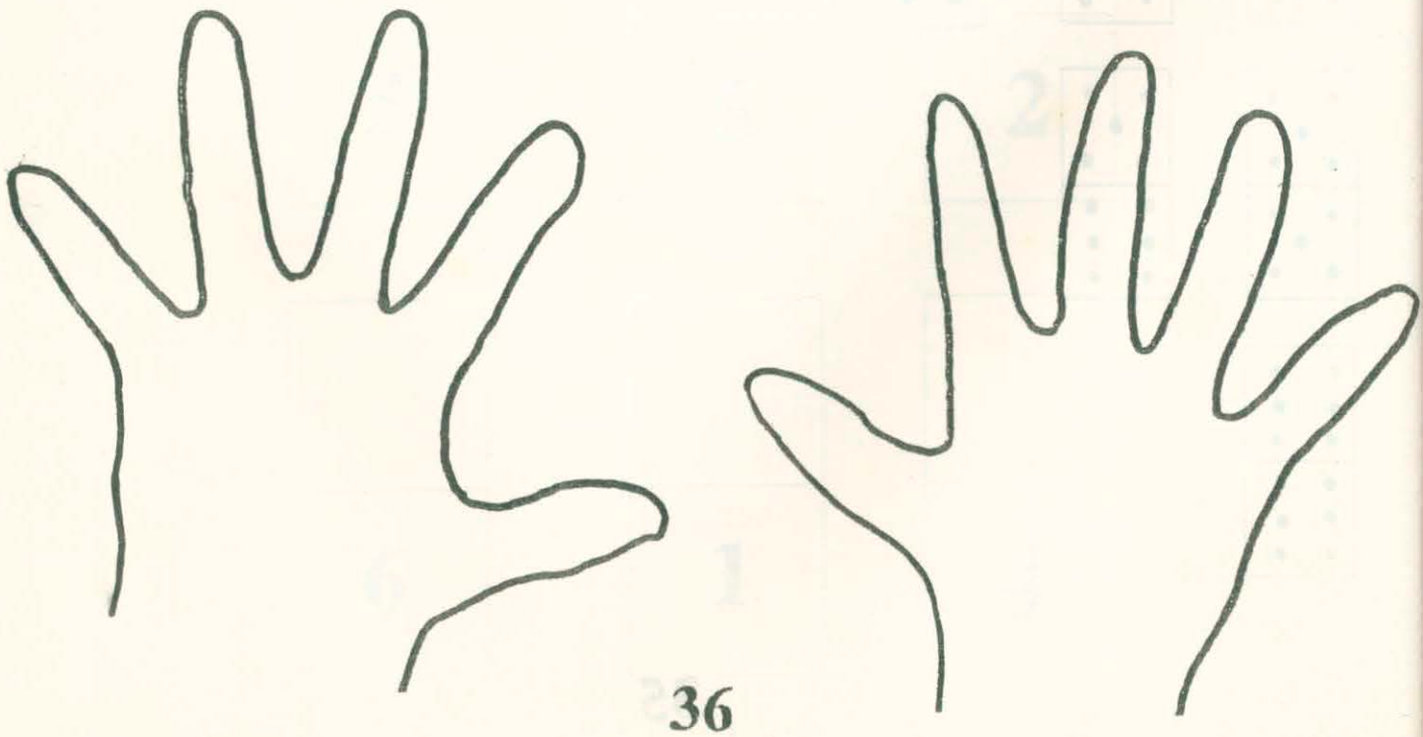

Vamos fazer com as mãos o que o desenho mostra. Depois escreva a quantidade e o número:

Mãos	quantidade de dedos	número
	II	2
e		
e		
e		
e		

VAMOS ESCREVER OS NÚMEROS:

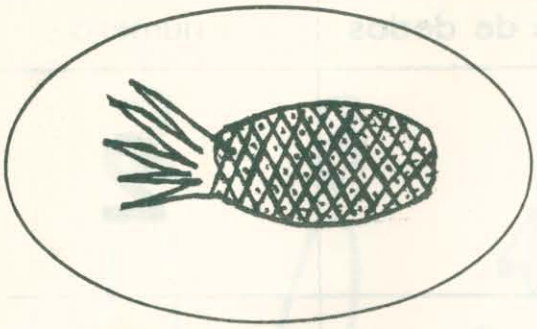

_____

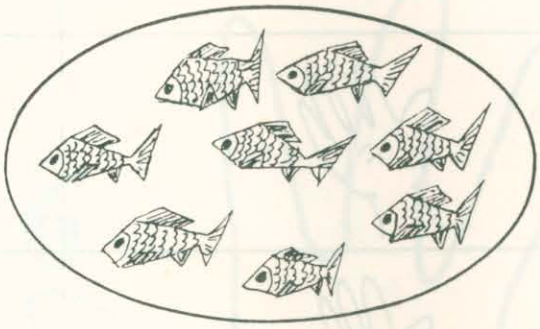

_____

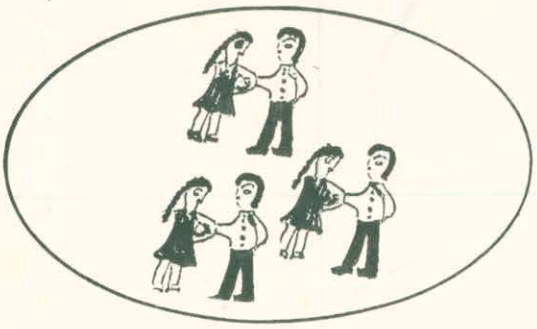

_____

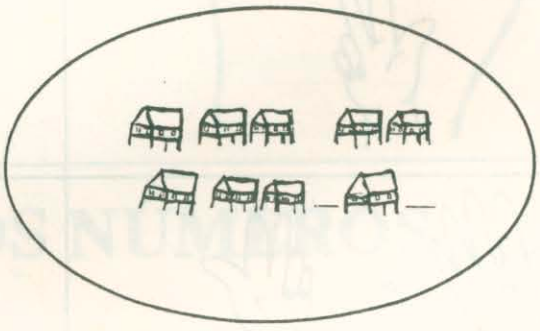

_____

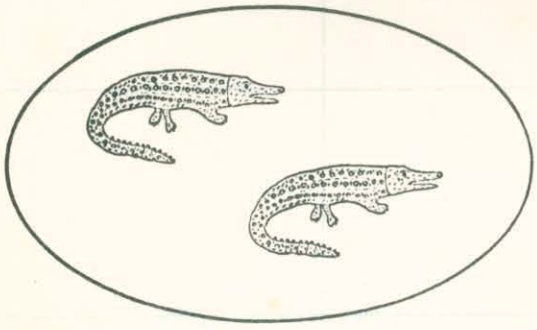

_____

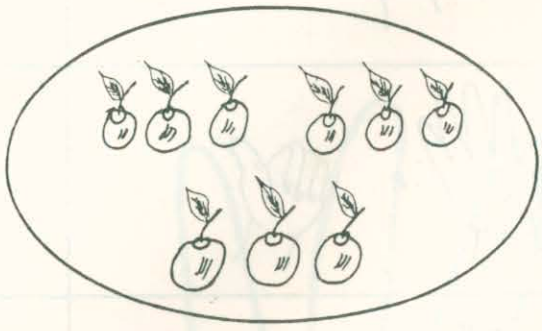

_____

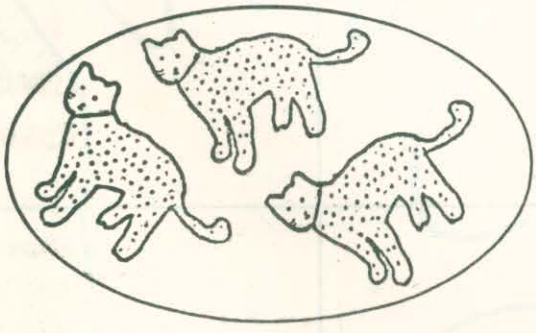

_____

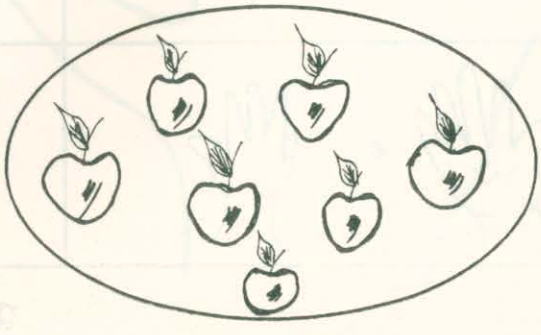

_____

VAMOS JOGAR PEGAR - VARETAS

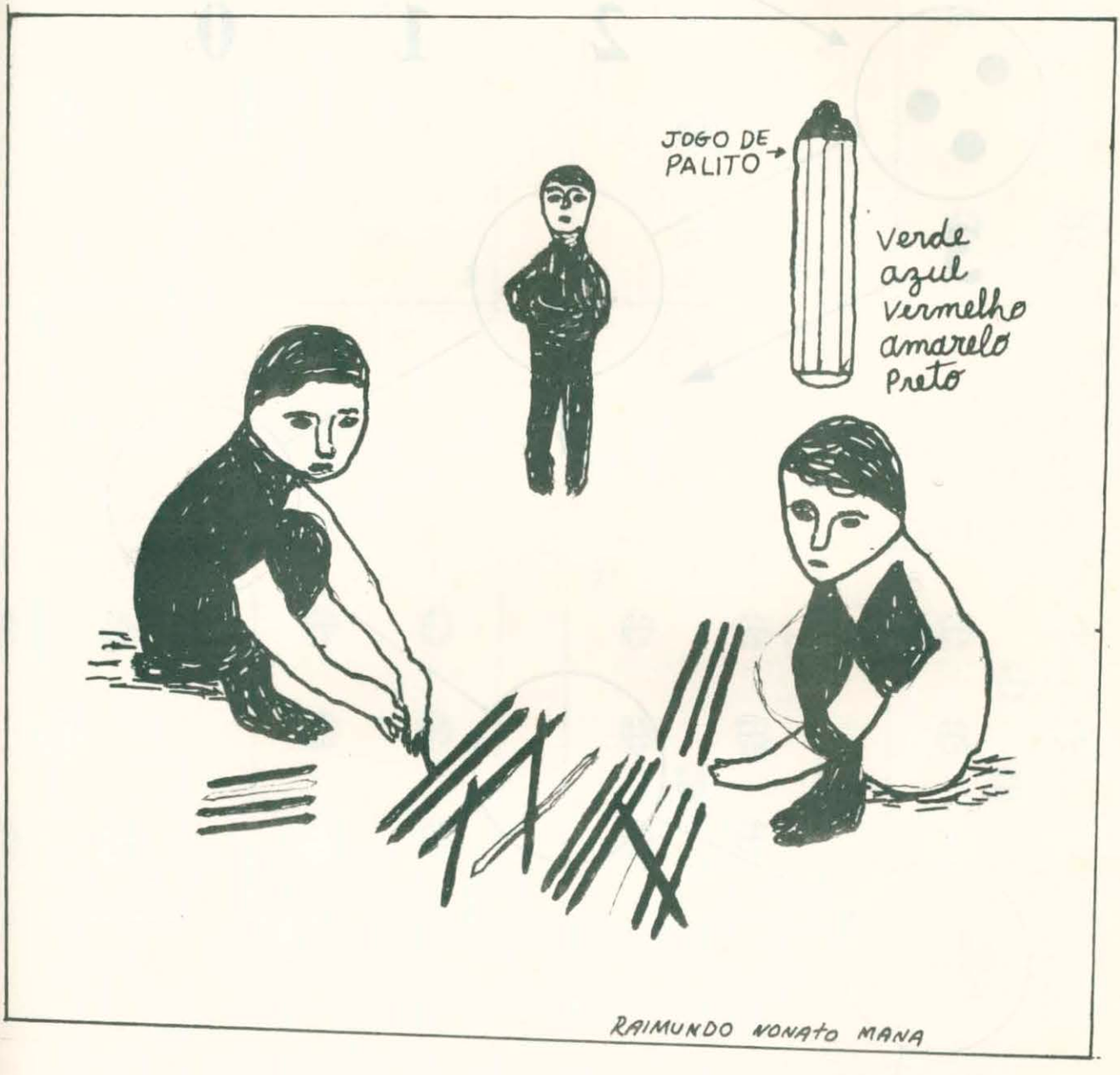

Campeão : _____

DESENHAR MAIS UM

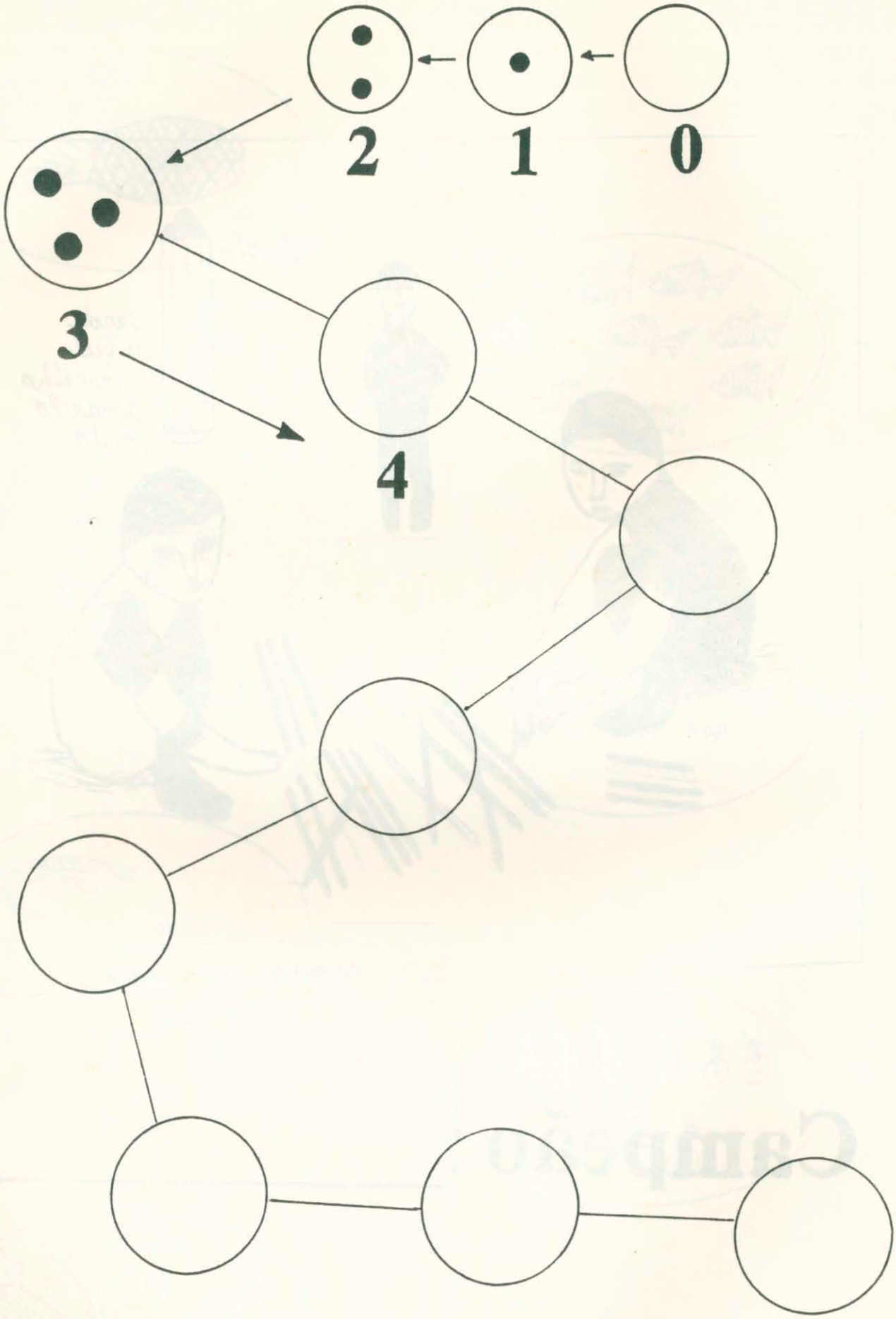

VAMOS CONHECER O BARALHO

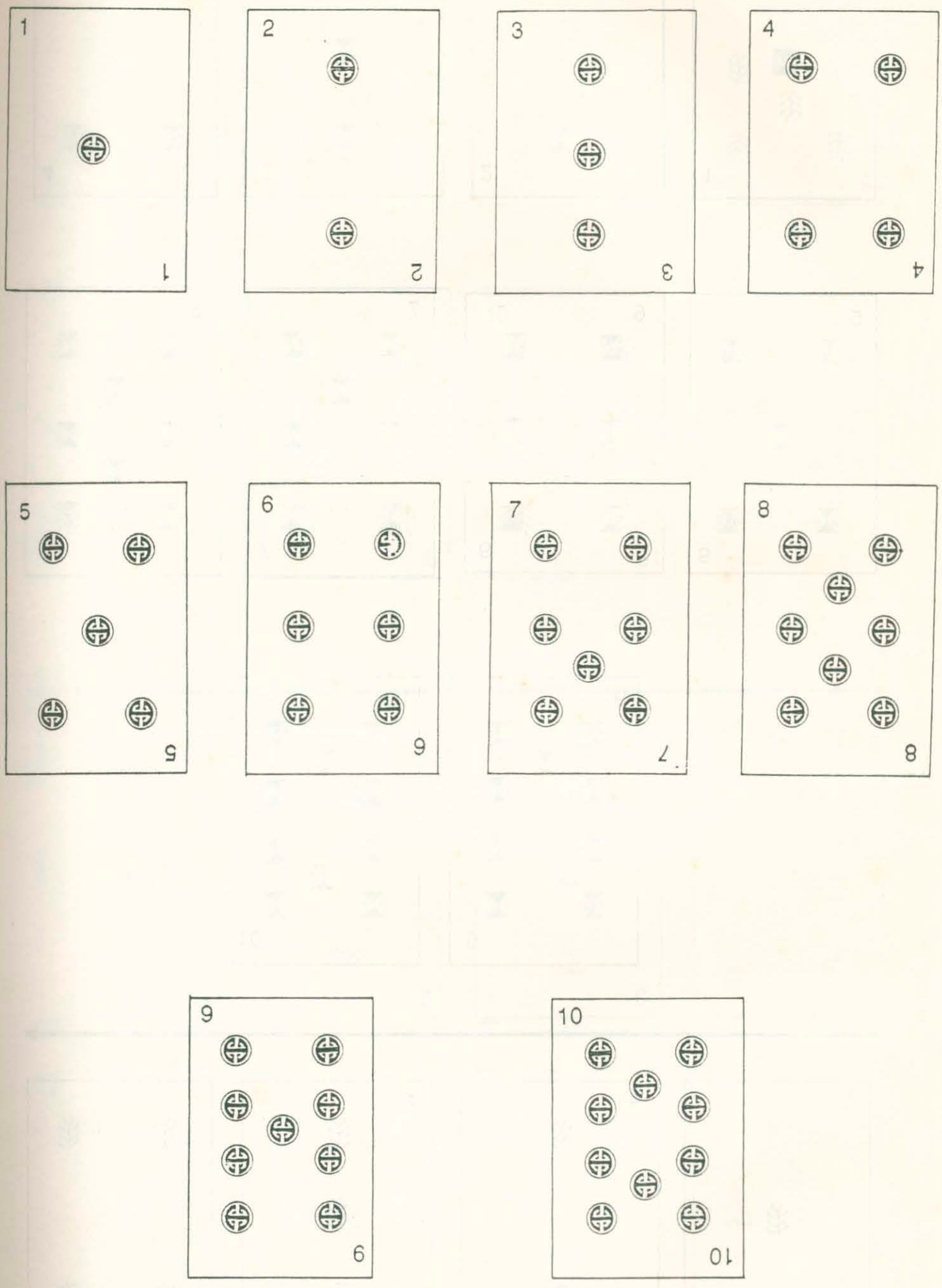

1
2
3
4
5
6
7
8
9
10

1
2
3
4

1
2
3
4
5
6
7
8
9
10

9
10

11
11
11
11

12
12
12
12

13
13
13
13

COLORIR DE ACORDO COM O NUMERO

3

8

0

6

1

5

2

7

4

6

COLORIR O NÚMERO MAIOR

5 4 7 1 9

COLORIR O NÚMERO MAIOR

1 3 6 2 4

COLORIR O NÚMERO MAIOR

10 3 4 9 8

5 3 1 2 4

COLORIR O NÚMERO MENOR

3 5 6 7 1

COLORIR O NÚMERO MENOR

2 7 4 0 2

COLORIR O NÚMERO MENOR

8 10 6 9 7

COLORIR O NÚMERO MENOR

5 9 3 8 4

COLORIR OS NÚMEROS MAIORES QUE 3

1 3 6 2 5

COLORIR OS NÚMEROS MAIORES QUE 5

9 5 1 7 2

COLORIR OS NÚMEROS MAIORES QUE 1

1 8 0 6 4

COLORIR OS NÚMEROS MAIORES QUE 8

10 5 8 1 9

COLORIR OS NÚMEROS MENORES QUE 6

0 7 9 2 6

COLORIR OS NÚMEROS MENORES QUE 3

4 5 3 9 1

COLORIR OS NÚMEROS MENORES QUE 9

10 4 8 7 9

COLORIR OS NÚMEROS MENORES QUE 5

3 7 5 8 2

ESCREVA OS PRÓXIMOS NÚMEROS:

3, 4, 5, _____

0, 1, 2, _____

4, 5, 6, _____

5, 6, 7, _____

4, 5, 6, _____

ESCREVA OS NÚMEROS QUE VEM ANTES:

_____ 4, 5, 6

_____ 2, 3, 4

_____ 7, 8, 9

_____ 6, 7, 8

COLORIR 3 FRUTAS

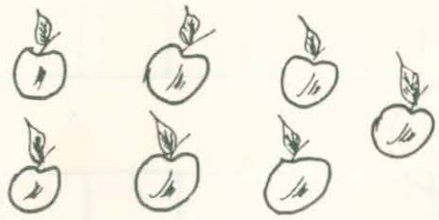

FICARAM _____ SEM COR

COLORIR 5 BICHOS

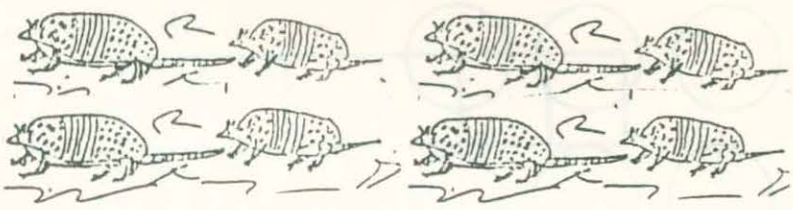

FICARAM _____ SEM COR

COLORIR 4 BICHOS

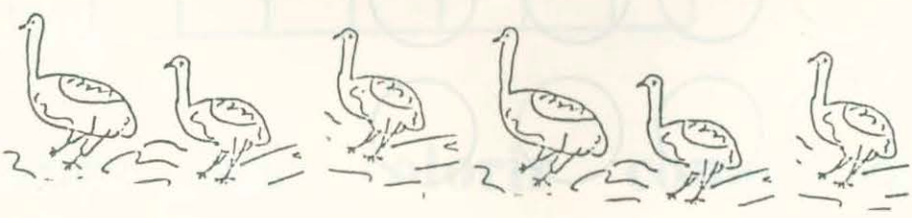

FICARAM _____ SEM COR

COLORIR AS BOLAS COM DUAS CORES DIFERENTES

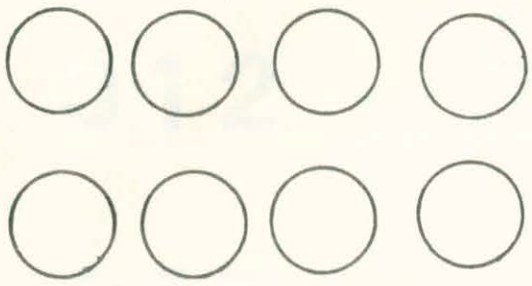

FICARAM ____ BOLAS
FICARAM ____ BOLAS

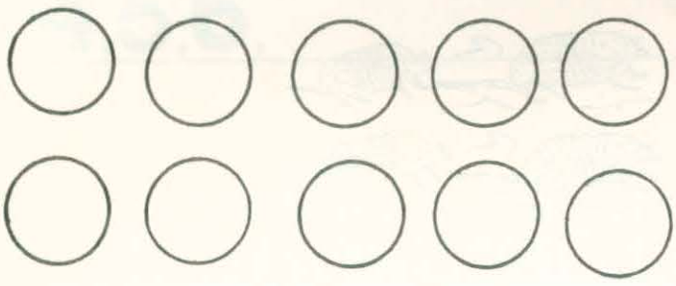

FICARAM ____ BOLAS
FICARAM ____ BOLAS

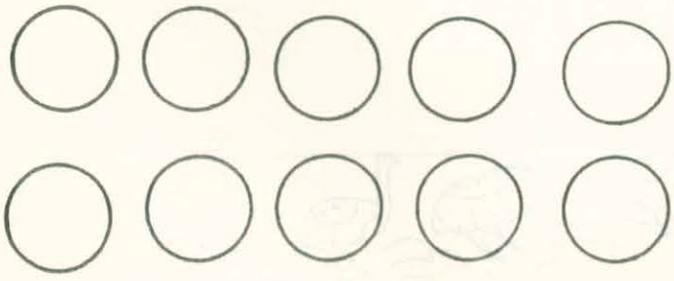

FICARAM ____ BOLAS
FICARAM ____ BOLAS

VAMOS COLORIR COM AS CORES DIFERENTES

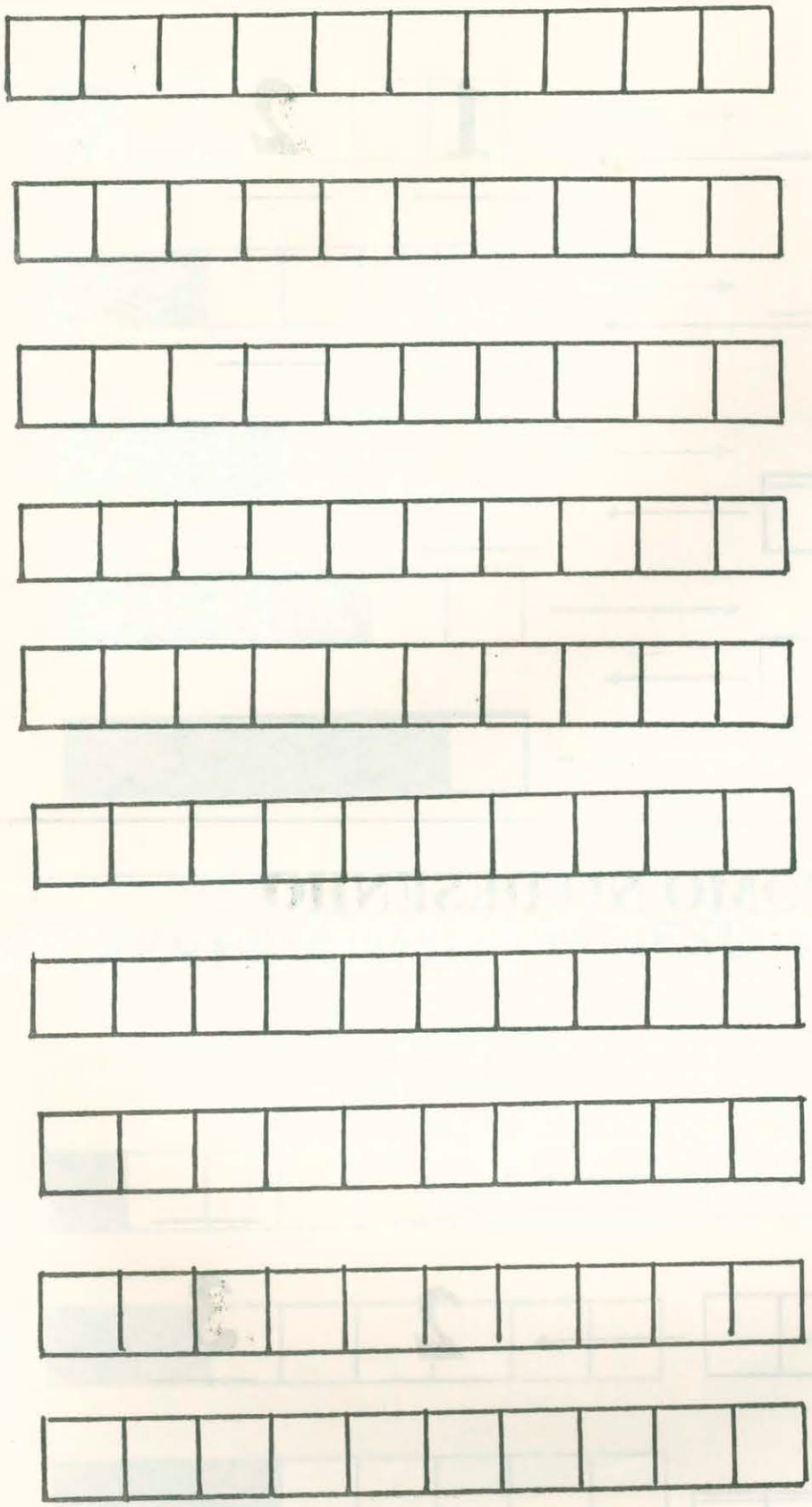

A criança vai colorir como quiser os quadradinhos.

ESCREVER COMO NO DESENHO

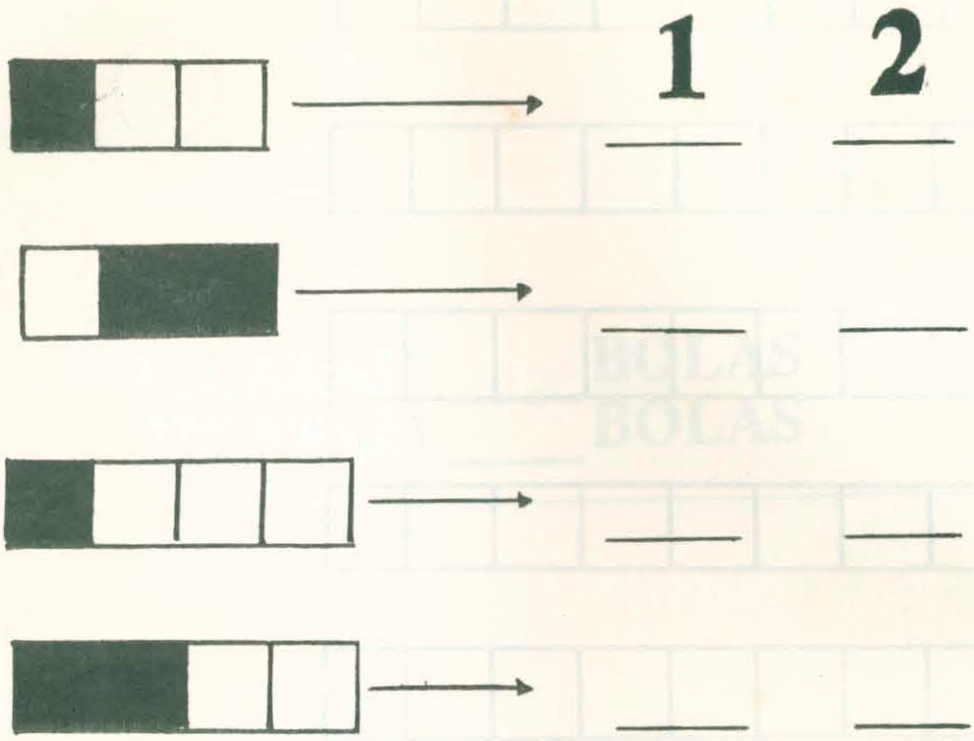

ESCREVER COMO NO DESENHO

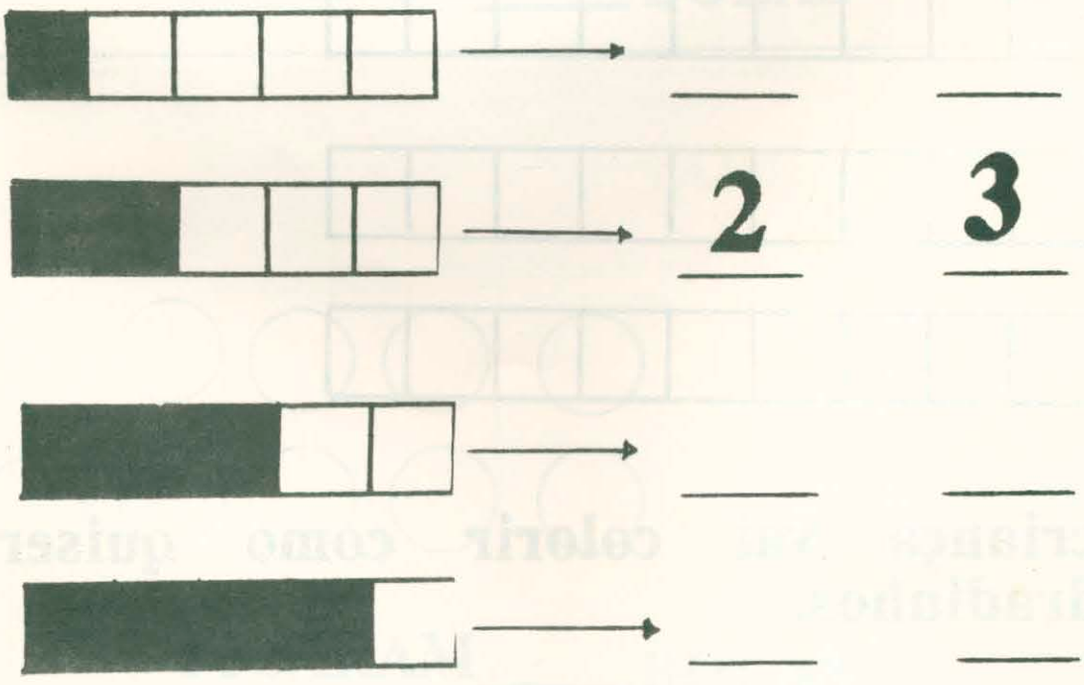

ESCREVER COMO NO DESENHO

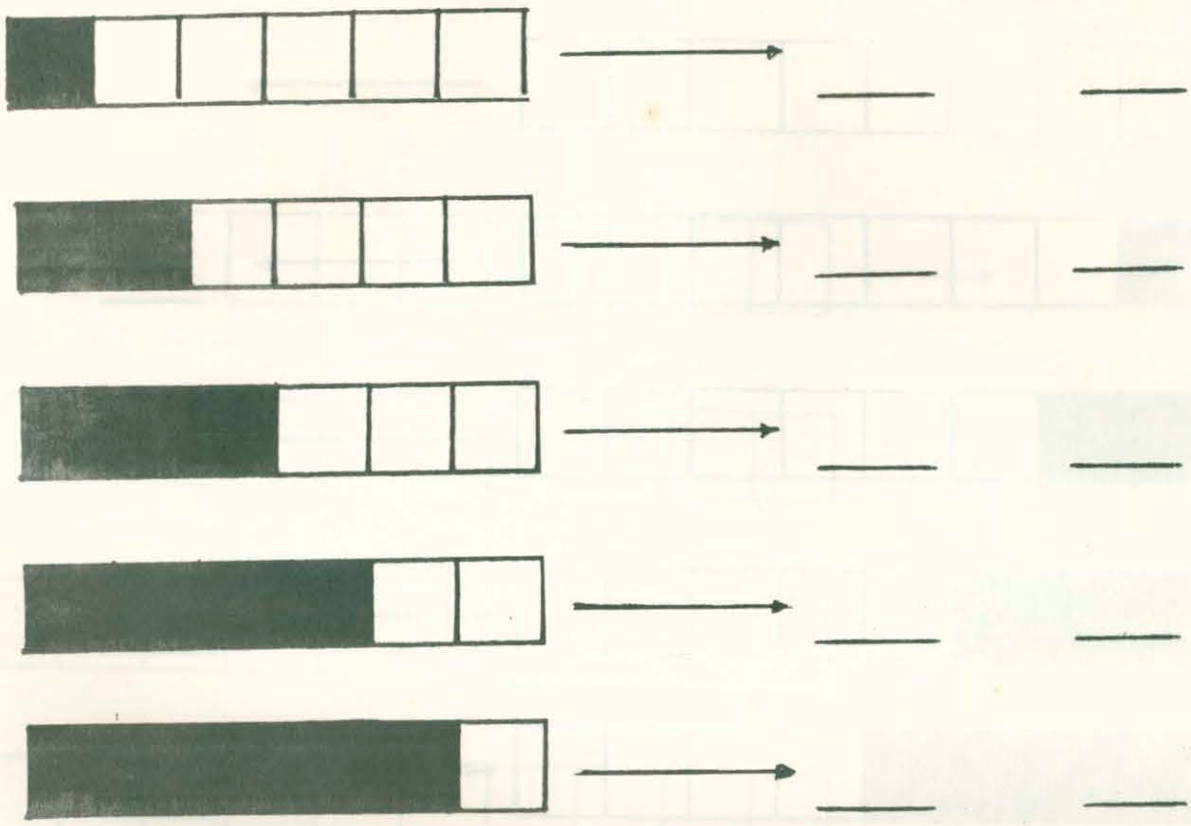

ESCREVER COMO NO DESENHO

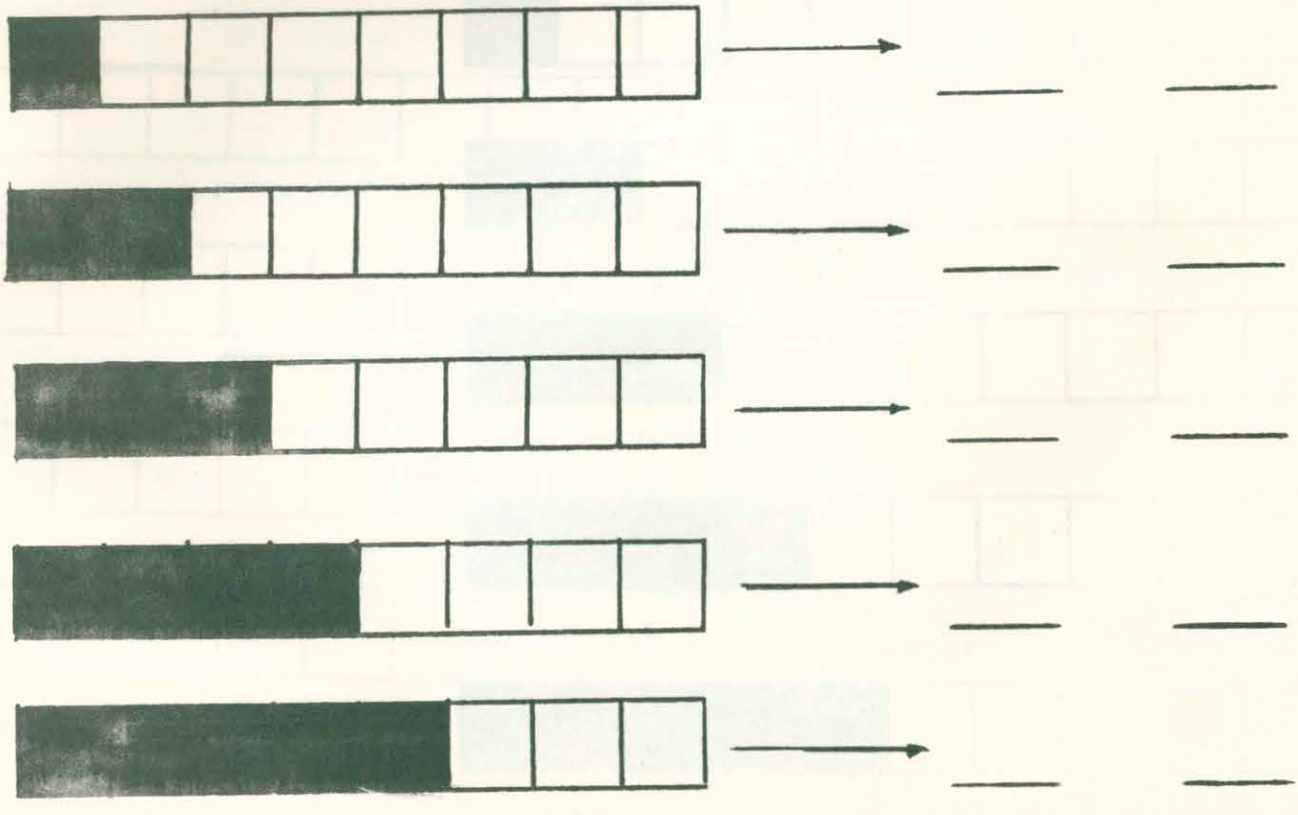

ESCREVER COMO NO DESENHO

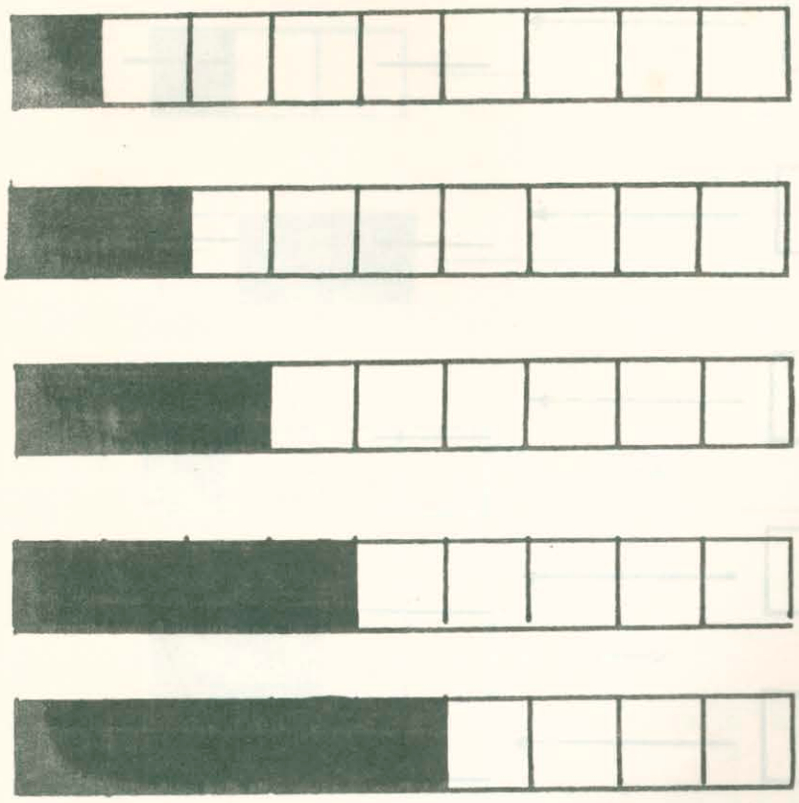

ESCREVER COMO NO DESENHO

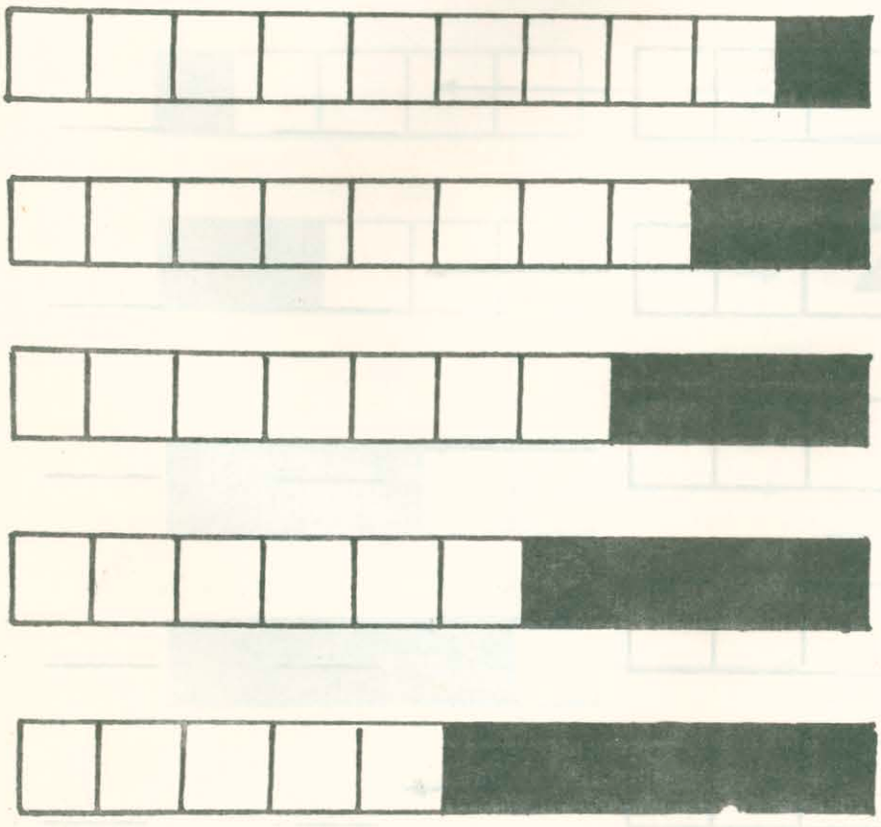

FAÇA SOMA

VAMOS FAZER SOMA

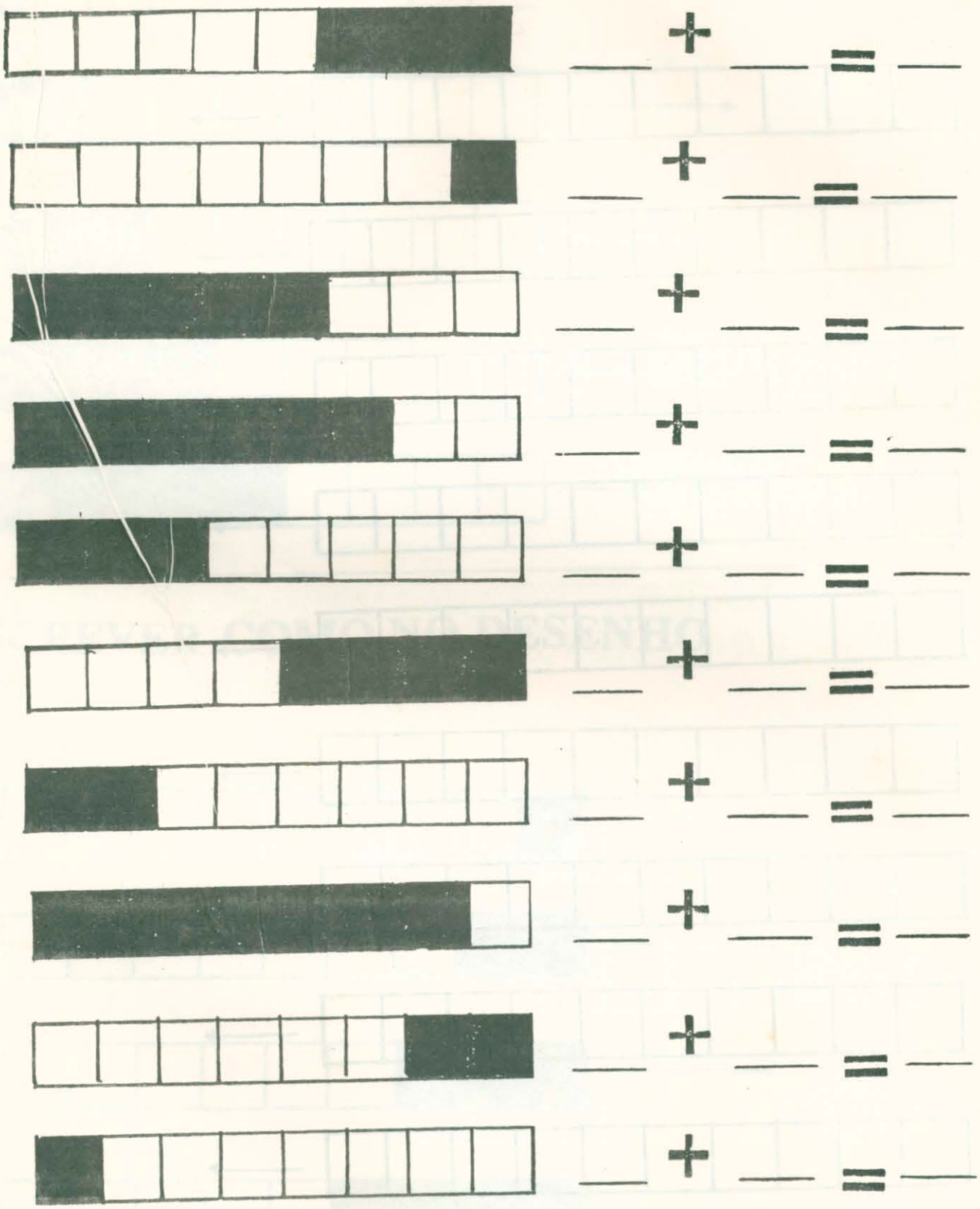

VAMOS FAZER SOMA

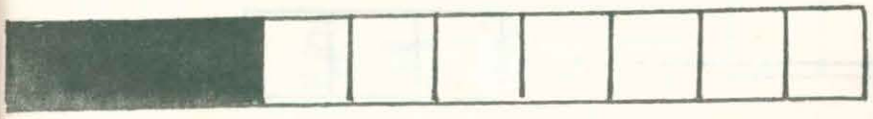

___ + ___ = ___

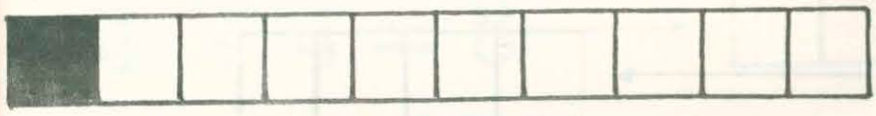

___ + ___ = ___

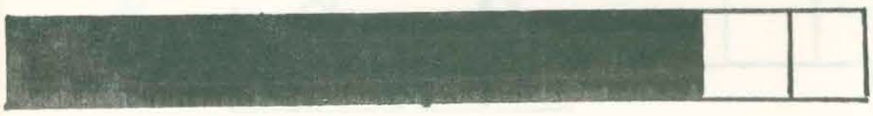

___ + ___ = ___

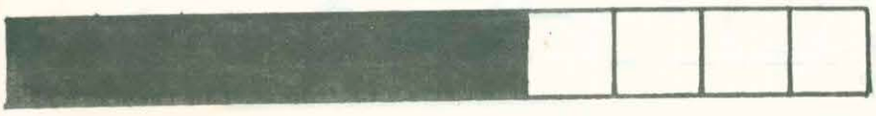

___ + ___ = ___

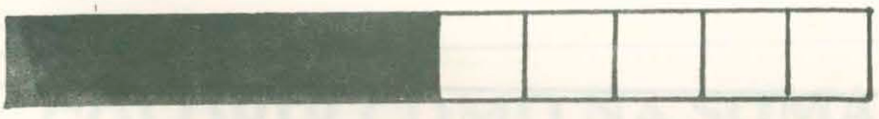

___ + ___ = ___

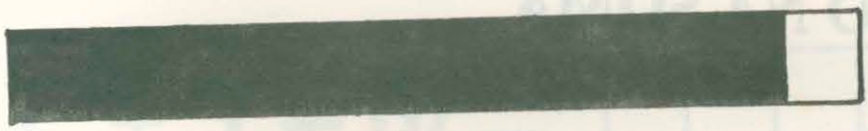

___ + ___ = ___

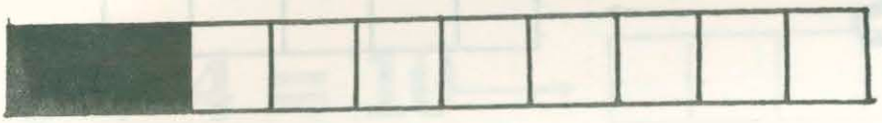

___ + ___ = ___

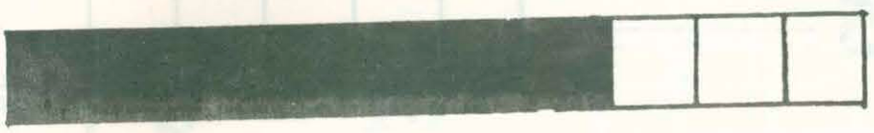

___ + ___ = ___

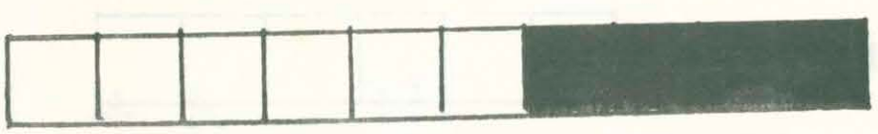

___ + ___ = ___

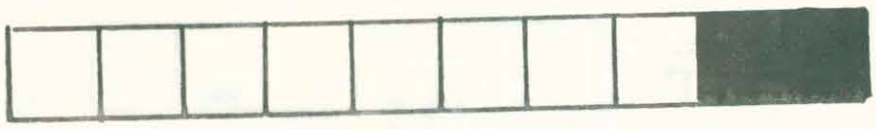

___ + ___ = ___

COLORIR COMO NA SOMA

1 + 2 = 3 →

2 + 1 = 3 →

1 + 3 = 4 →

2 + 2 = 4 →

3 + 1 = 4 →

COLORIR COMO NA SOMA

2 + 3 = 5 →

1 + 4 = 5 →

1 + 5 = 6 →

2 +4 = 6 →

3 + 3 = 6 →

COLORIR COMO NA SOMA

2 + 6 = 8 →

3 + 5 = 8 →

4 + 4 = 8 →

5 + 3 = 8 →

6 + 2 = 8 →

COLORIR COMO NA SOMA

1 + 9 = 10 →

6 + 4 = 10 →

5 + 5 = 10 →

2 + 8 = 10 →

3 + 7 = 10 →

6 + 4 = 10 →

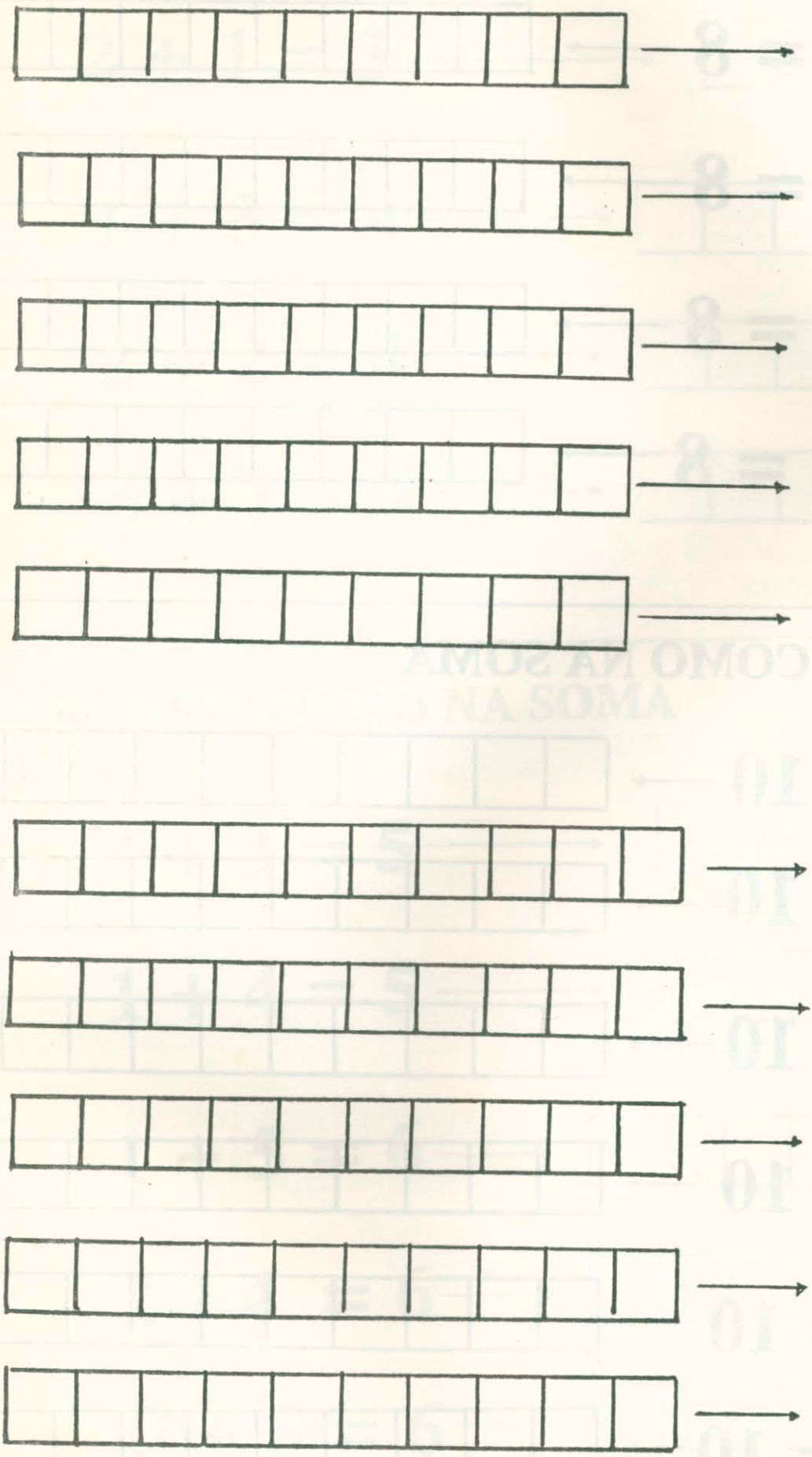

COLORIR DE CORES DIFERENTES E FAZER AS SOMAS
de acordo com o que coloriu.

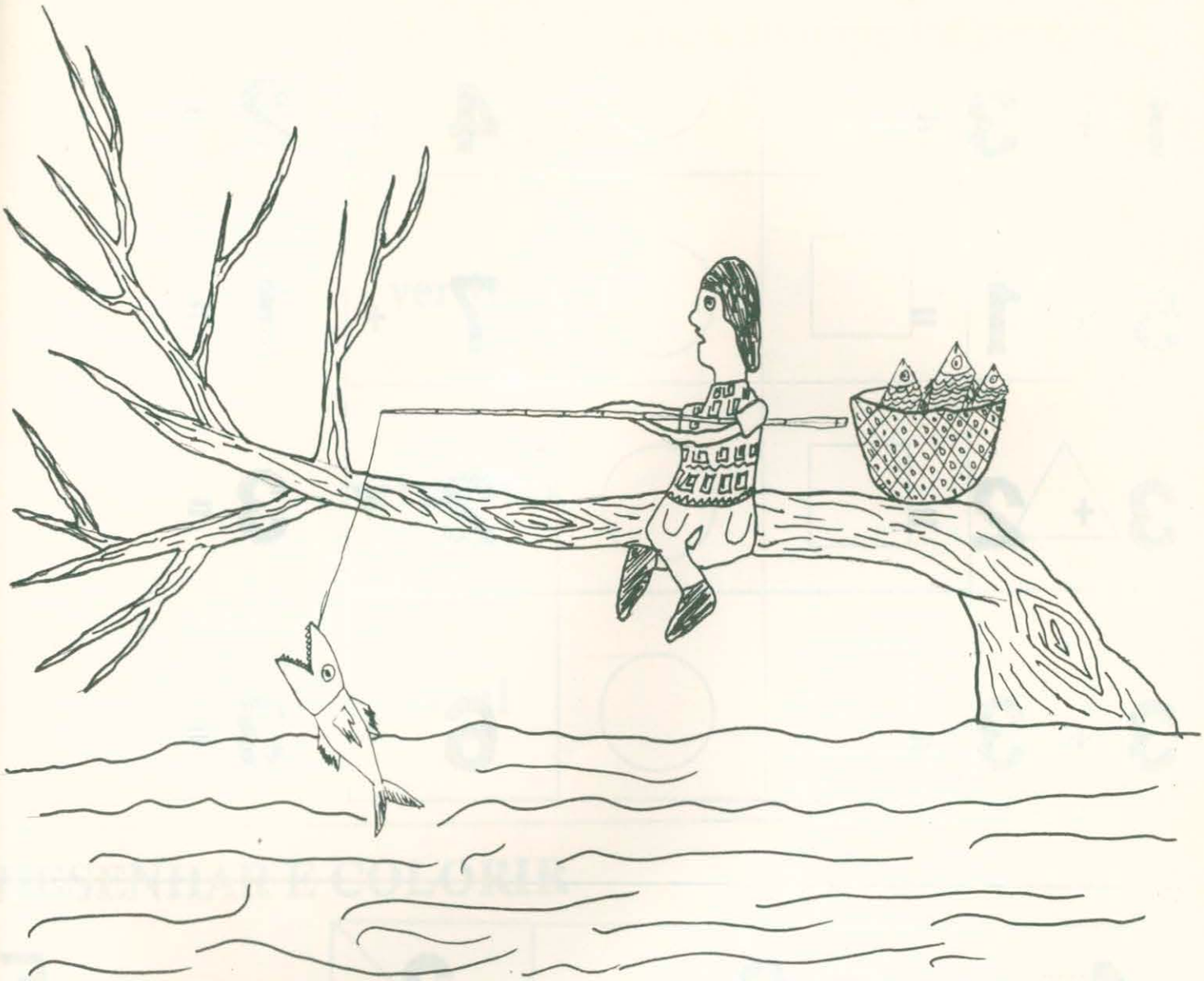

MANÁ ESTÁ PESCANDO. JÁ PESCOU 3 PEIXES:

AGORA PESCOU MAIS UM PEIXE.

QUANTOS PEIXES FICARÃO NO CESTO?

FAÇA AS CONTAS:

1 + 3 =

4 + 2 =

5 + 1 =

7 + 1 =

3 + 2 =

2 + 3 =

3 + 3 =

6 + 3 =

---

4 + 4	2 + 1	3 + 5	5 + 3

---

1 + 4	4 + 1	3 + 4	5 + 2

---

6 + 1	5 + 4	6 + 3	7 + 2

COLORIR

	○	□	△
verde	○	□	△
vermelho	○	□	△
azul	○	□	△

DESENHAR E COLORIR

	△	○	□
verde			
vermelho			
azul			

VEJA A TABELA

+	1	2
1	2	3
2	3	4

COMPLETE A TABELA

+	3	4
4		
5		

+	1	2	3
3			
4			
5			

SIGA O MESTRE

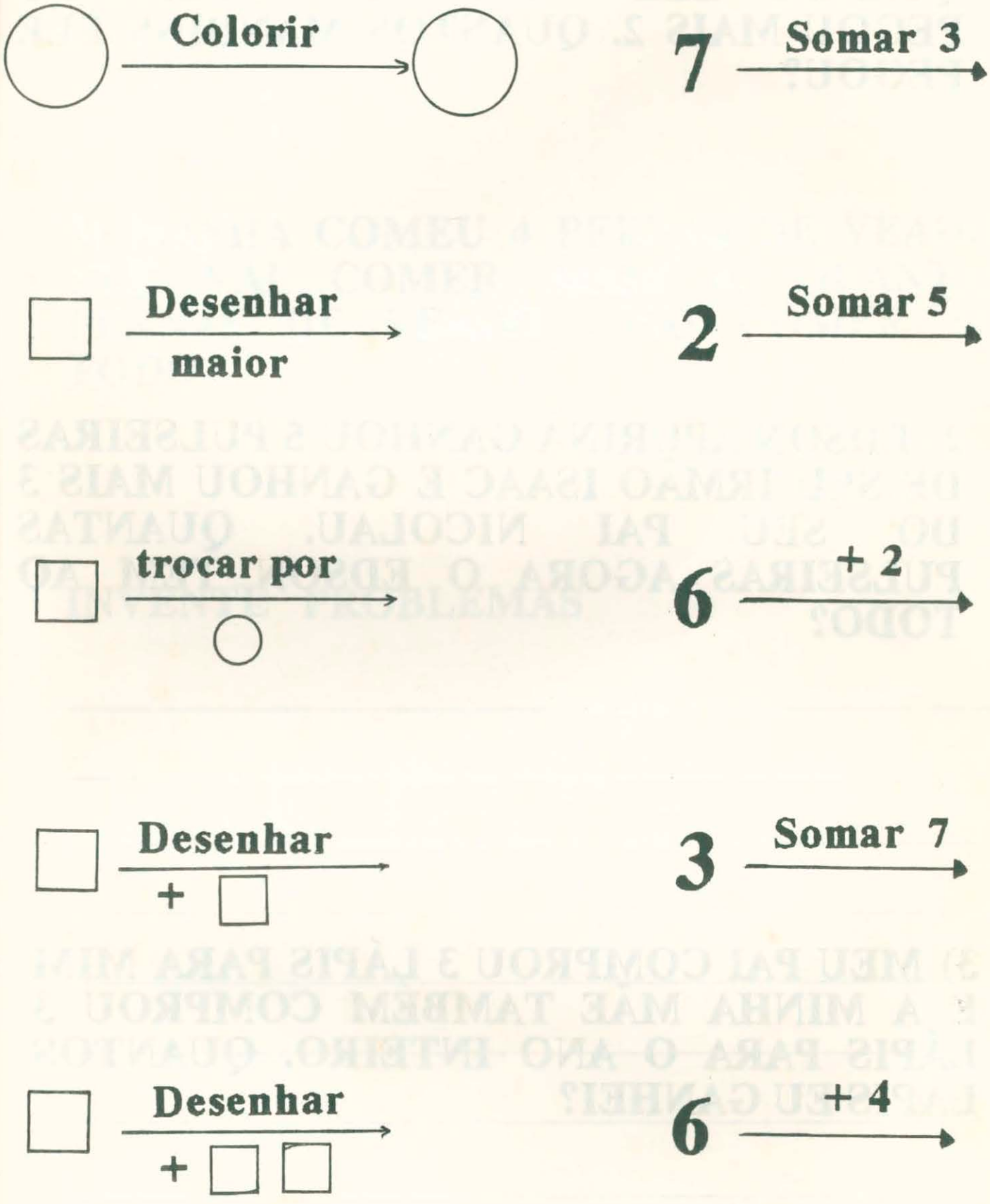

PROBLEMAS

1) UM DIA LÁZARO FOI MARISCAR NA PARTE DA MANHÃ PEGOU 3 MANDINS. QUANDO ELE ESTAVA VOLTANDO PEGOU MAIS 2. QUANTOS MANDINS ELE PEGOU?

2) EDSON APURINÃ GANHOU 5 PULSEIRAS DE SEU IRMÃO ISAAC E GANHOU MAIS 3 DO SEU PAI NICOLAU. QUANTAS PULSEIRAS AGORA O EDSON TEM AO TODO?

3) MEU PAI COMPROU 3 LÁPIS PARA MIM E A MINHA MÃE TAMBÉM COMPROU 3 LÁPIS PARA O ANO INTEIRO. QUANTOS LÁPIS EU GANHEI?

4) EU COMPREI 7 LITROS DE FARINHA. MEU PAI VAI TRAZER MAIS 2 LITROS. COM QUANTOS LITROS NÓS VAMOS FICAR ?

5) MASHÃ COMEU 4 PERNAS DE VEADO. ELE VAI COMER MAIS 4. QUANTAS PERNAS DE VEADO VAI COMER AO TODO?

INVENTE PROBLEMAS

Direitos autorais:

Professores índio do Acre:

Kaxinawá: José Mateus Itsairu, Edson Ixã, Noberto Tene, Maya, Anastacio Bane, Isaias Ibã, Paulo Siã, Raimundo e Nicolau Maná, Fatima Buke e Americo, Joaquim Maná, Francisco Makari, Francisco Dasu, Assis Mashã, Valdir Tui, Francisco Mario Txuã, Josimar Tui, Valdemir Mateus e Manoel Sabóia Ame.

Katukina : Bejamim André

Apurinã : Geraldo Aiwa, Jorge Avelino e Antonio Olavo

Jaminawa : Julio Isudawa e Edson Jaminawa

Yawanawá : Francisco Chicó e Fernando Luiz

Manchineri : Jaime Llullu e Genesio Manchineri

Shawanawa: Antonio Eutxani

Ashanika : Isaac Pianco

Comisssão Pró-Índio do Acre - Setor de Educação
R. Manoel Cesário - 182, Capoeira
Rio Branco - Acre
CEP. 69.910-020
Fone (068) 224-1426

Levantamento, organização e diagramação
Kleber Gesteira Matos

Digitação:
Joaquim Tashkã Yawanawa

Apoio: Oxfam - Recife
PMACI
Rainforest Foundation - OD - Noruega

Impresso:
CPIAC - gráfico Janio Ferreira

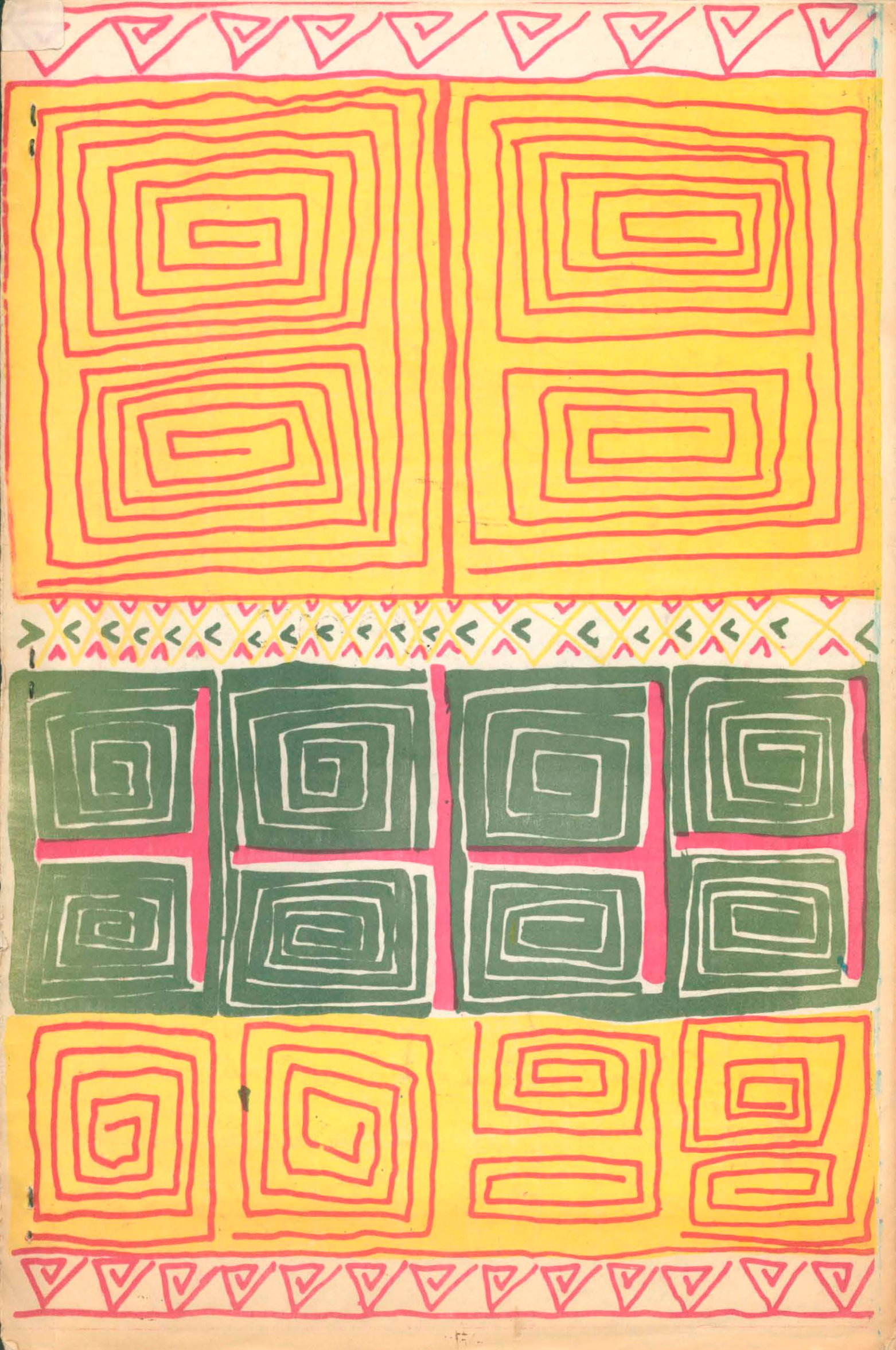